Maths Online Lesson

Wk. beg. 27.04.20

ASD Summer 1 Term

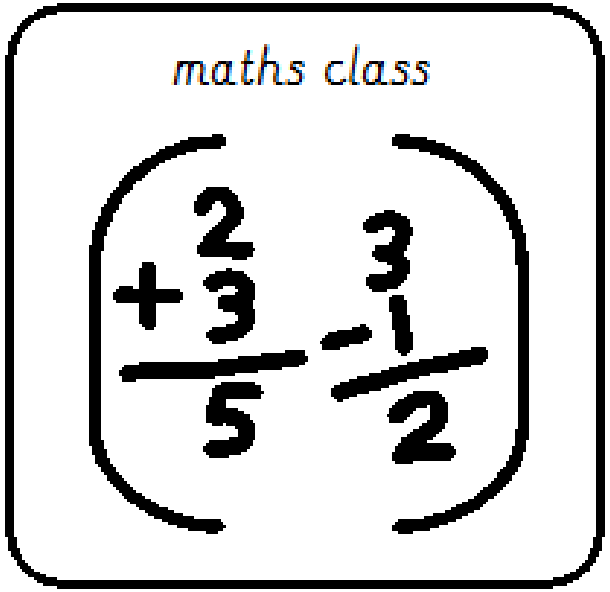

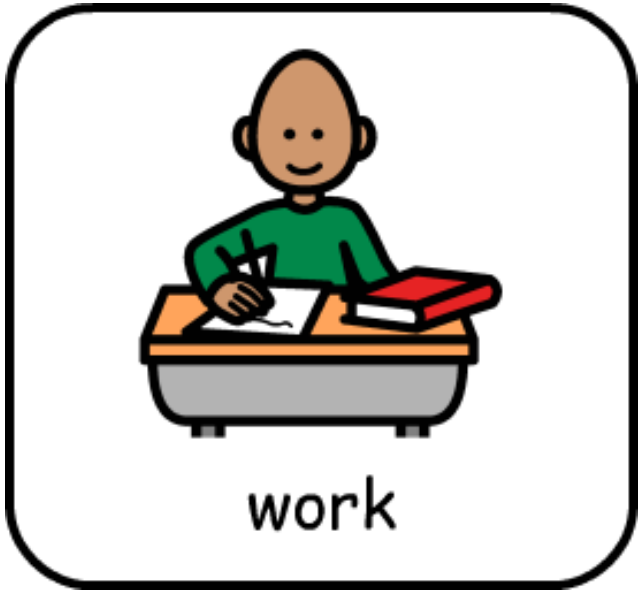

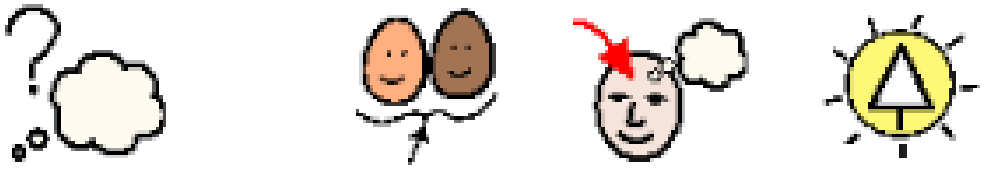

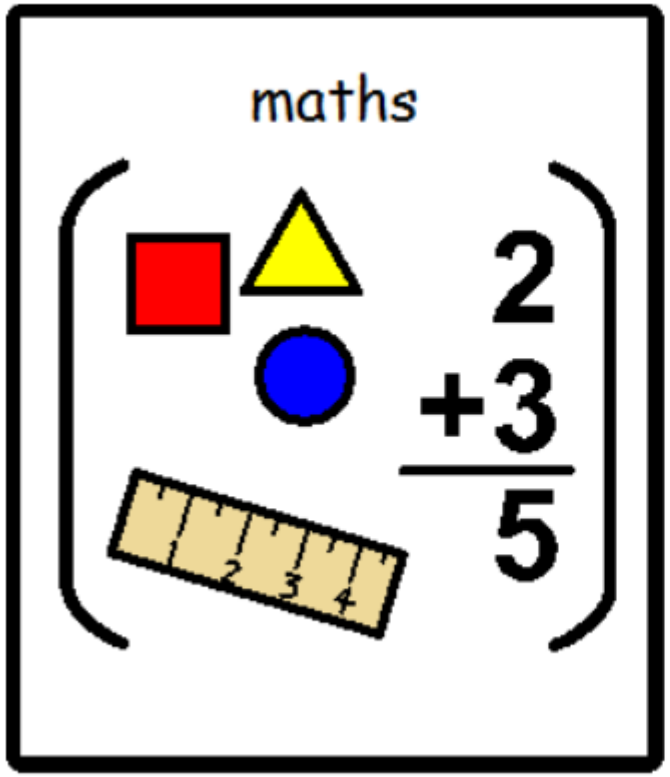

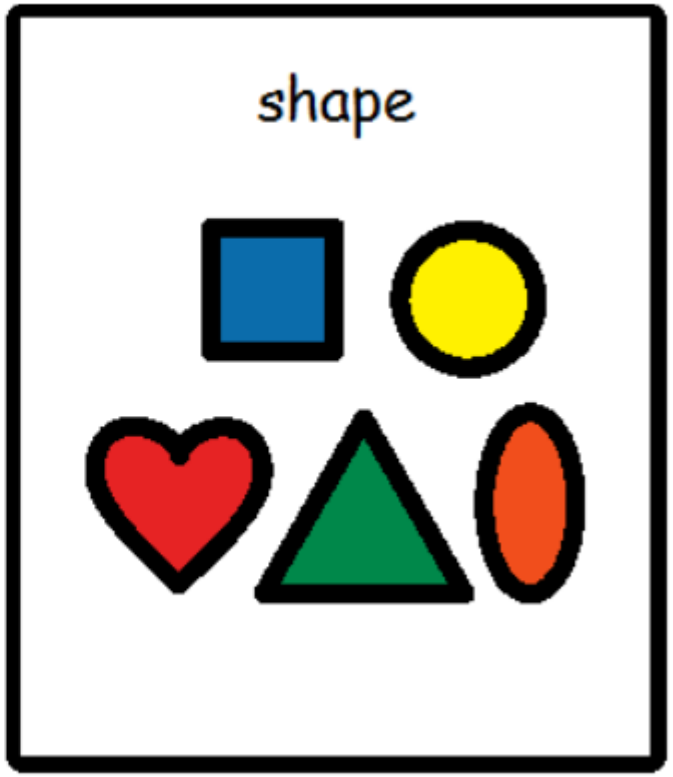

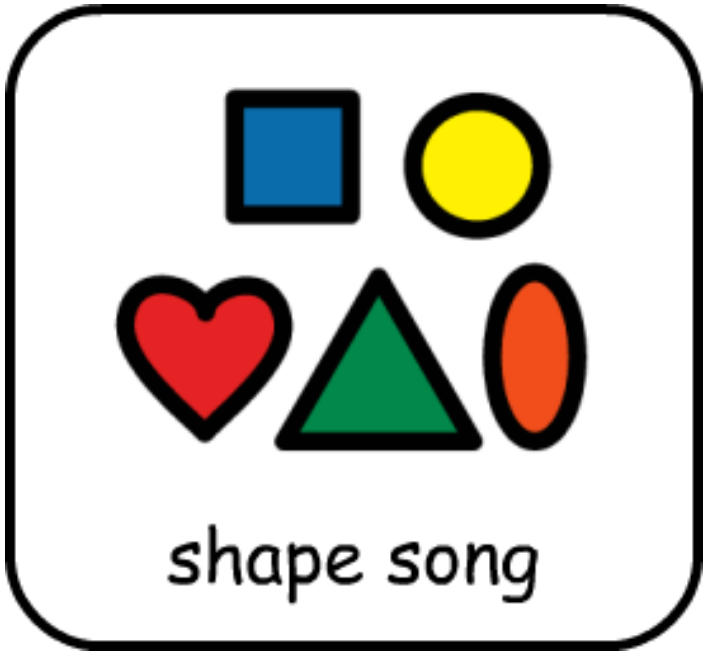

What are we learning today?

2D https://www.youtube.com/watch?v=WTeqUejf3D0

3D https://www.youtube.com/watch?v=ZnZYK83utu0

Maths Activities

How to use – Find the slides that best suit your child and help them to complete the activities. You can complete more than one activity if appropriate.

Key words:

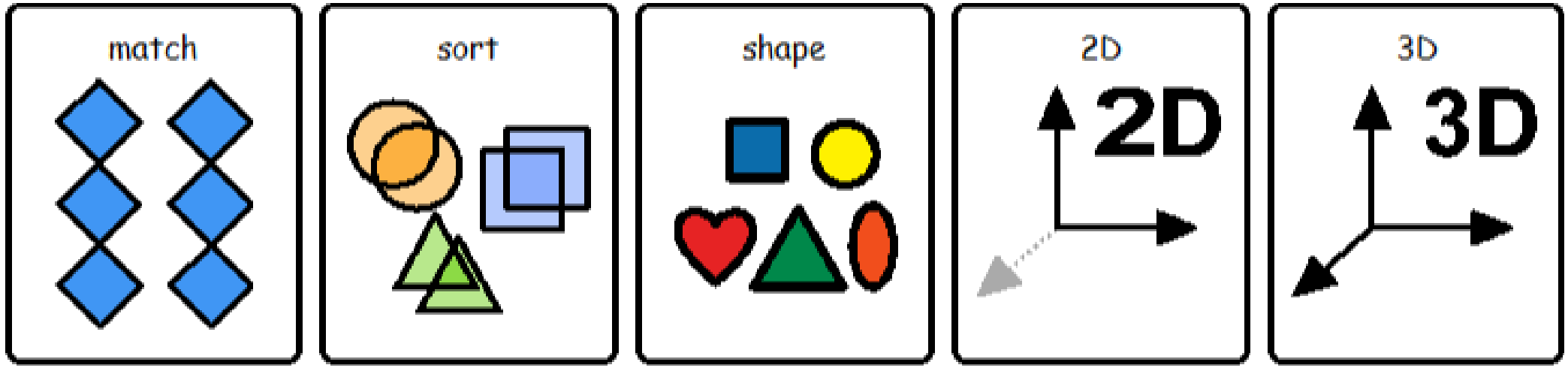

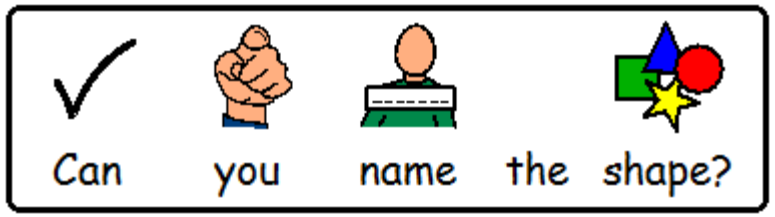

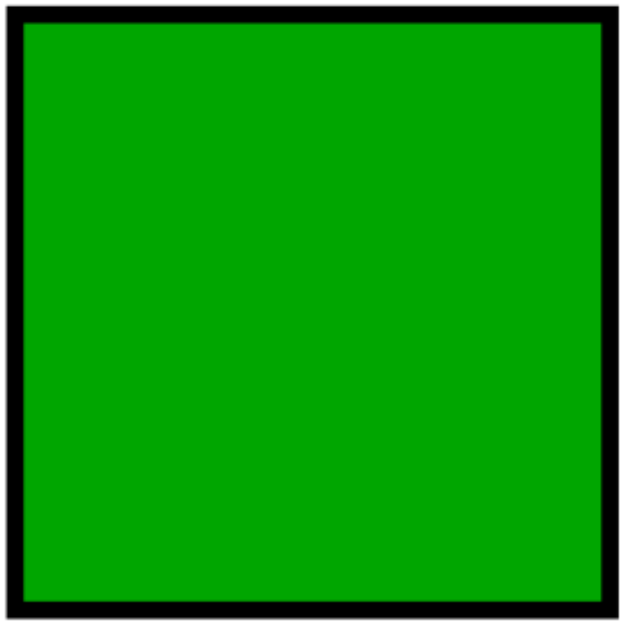

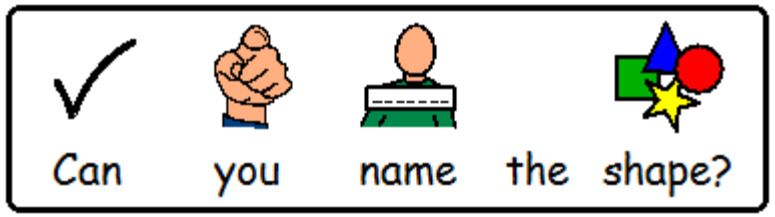

Can
you
name
the
shape?

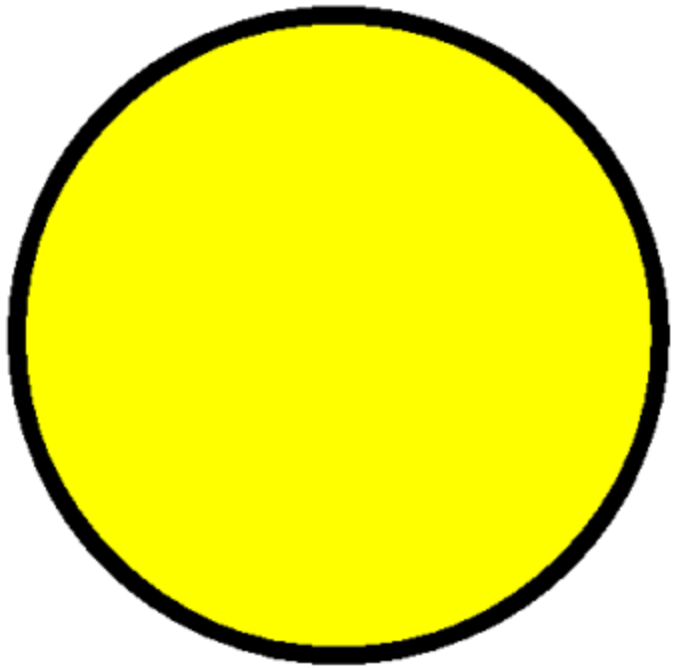

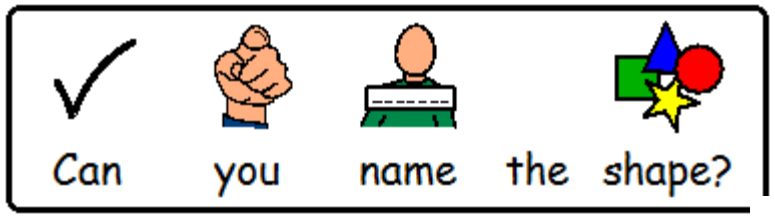

Can
you
name
the
shape?

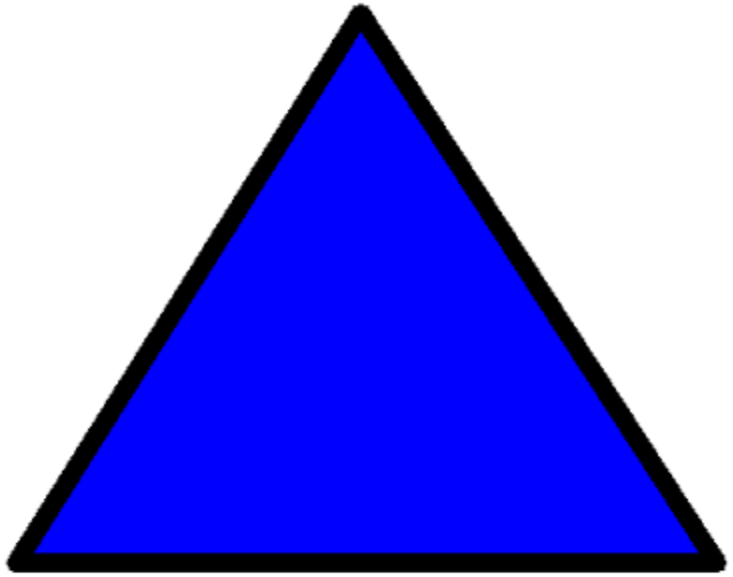

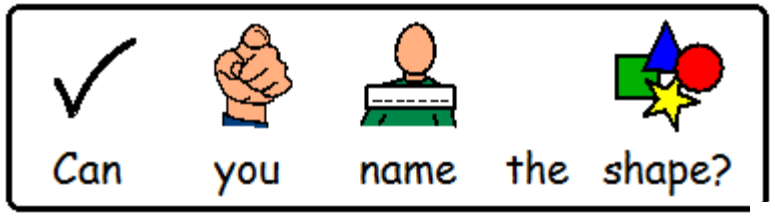

Can you name the shape?

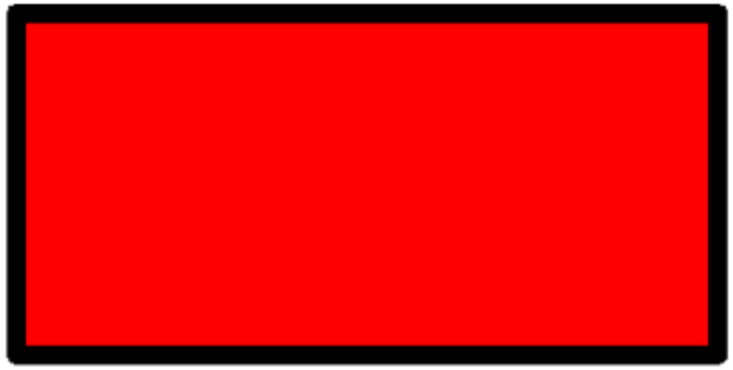

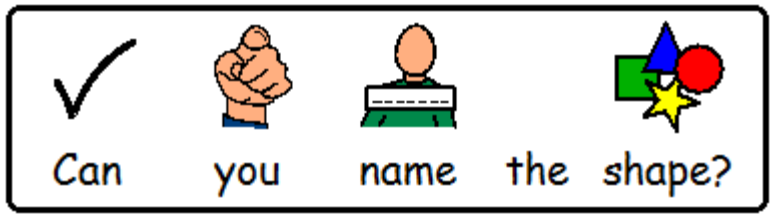

Can
you
name
the
shape?

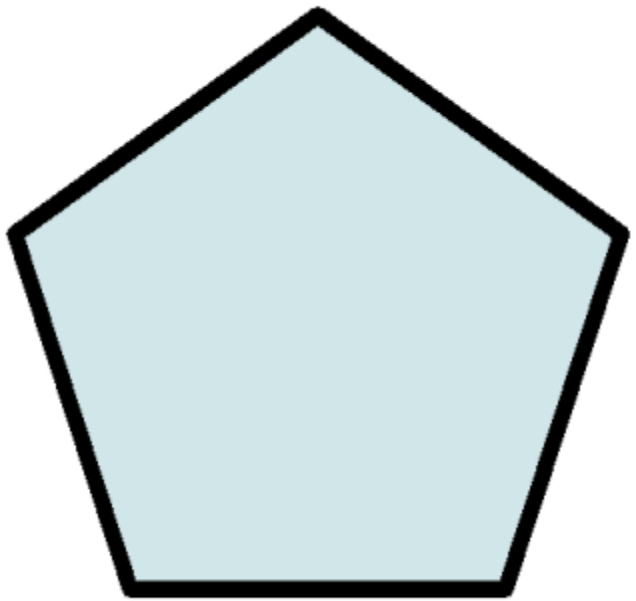

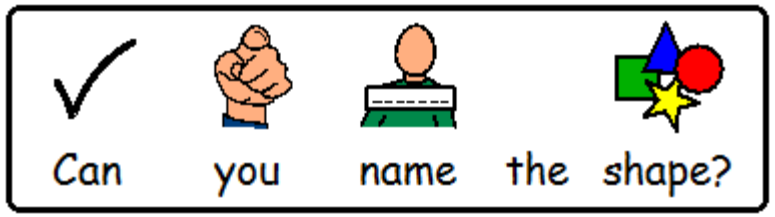

Can you name the shape?

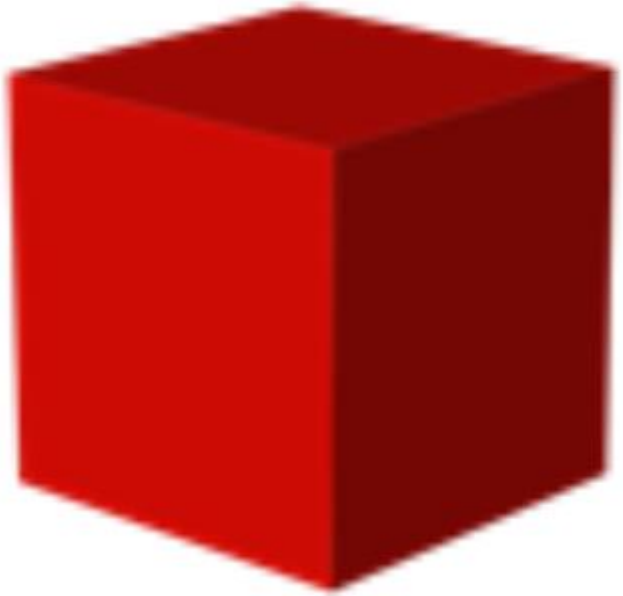

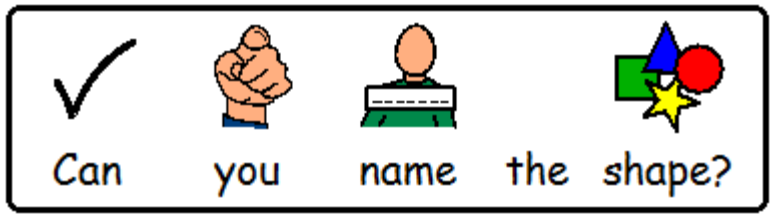

Can
you
name
the
shape?

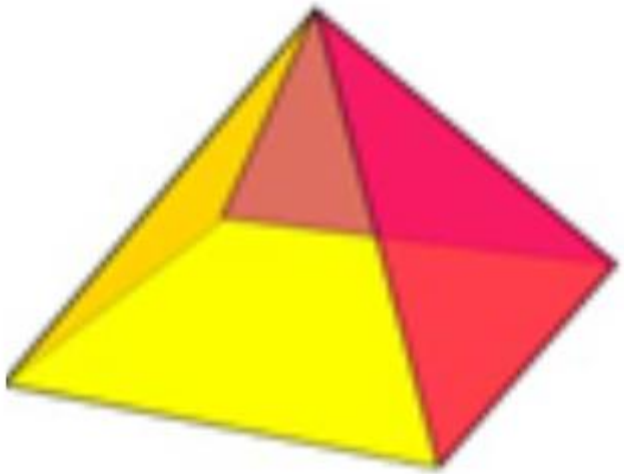

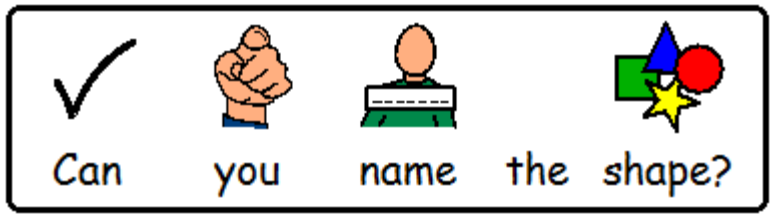

Can
you
name
the
shape?

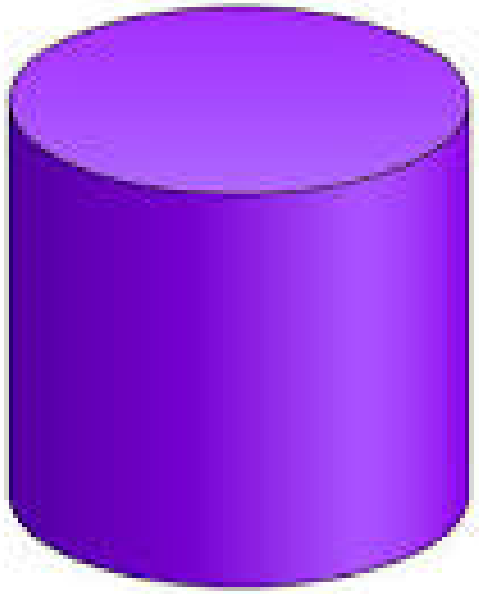

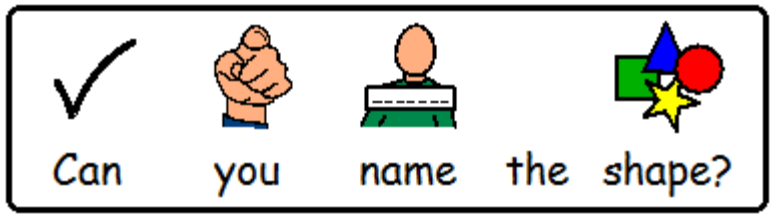

Can
you
name
the
shape?

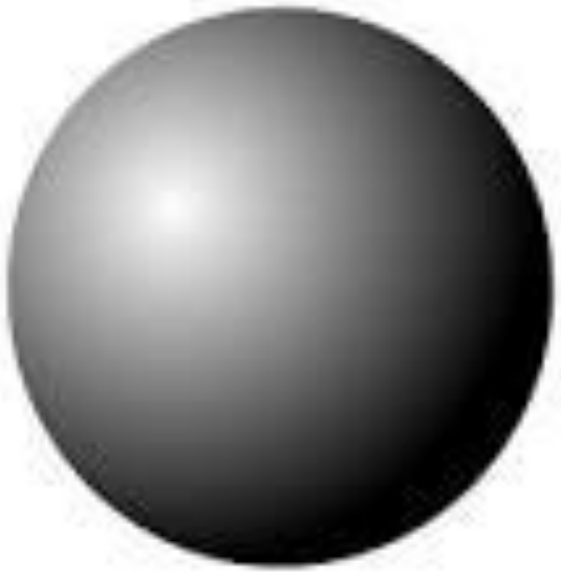

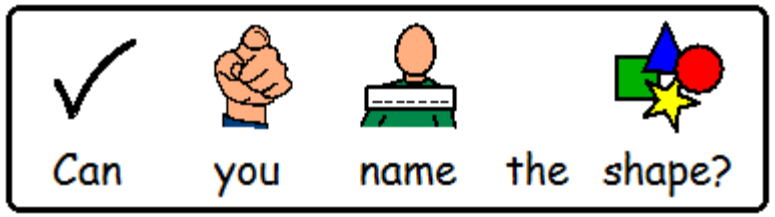

Can
you
name
the
shape?

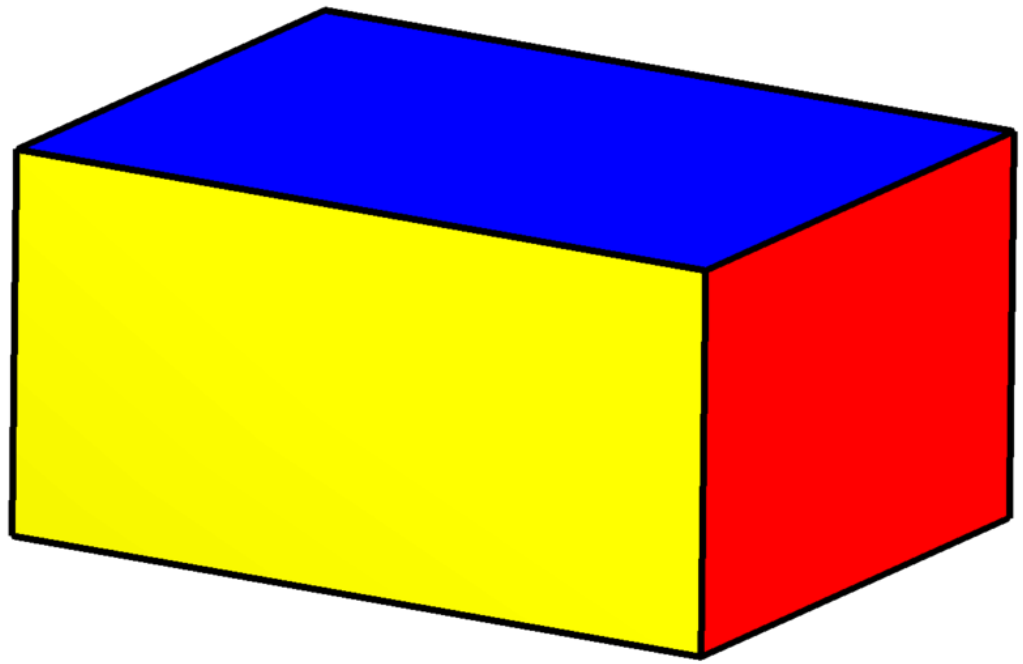

Can
you
name
the
shape?

Maths Activities

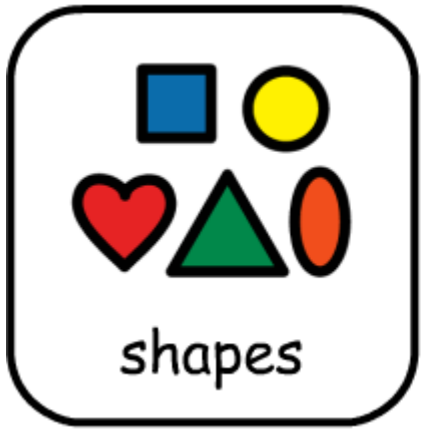

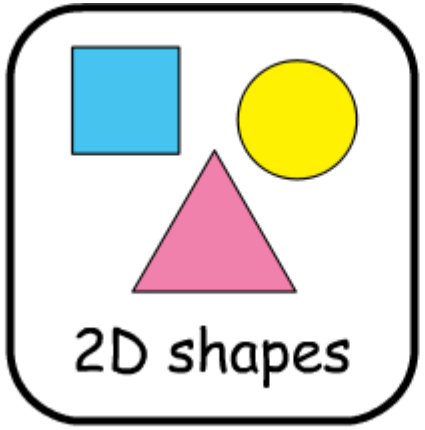

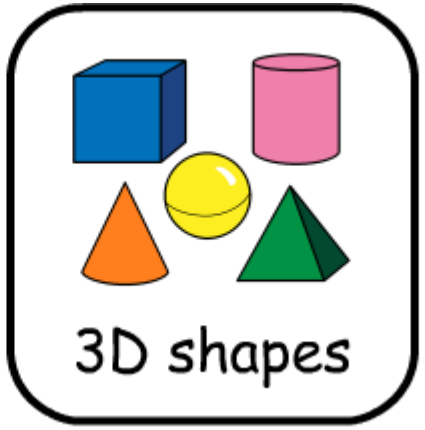

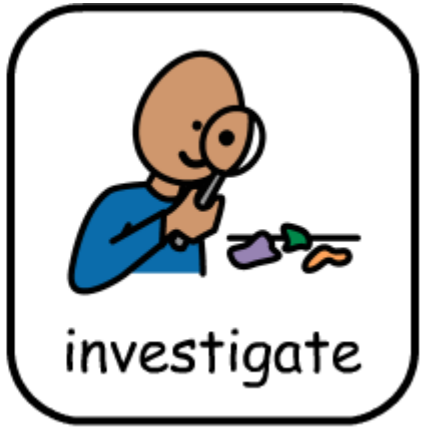

Can you look at the shapes around you?

Learning objectives

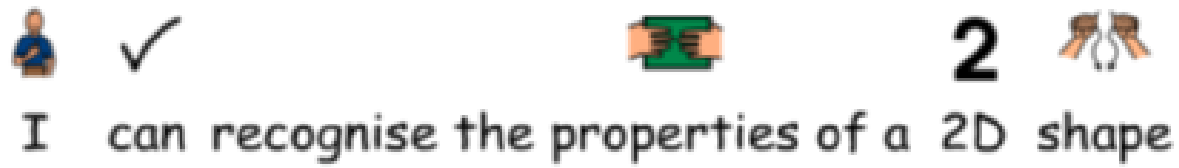

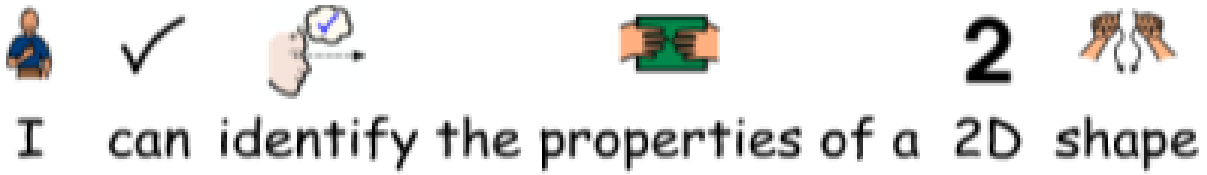

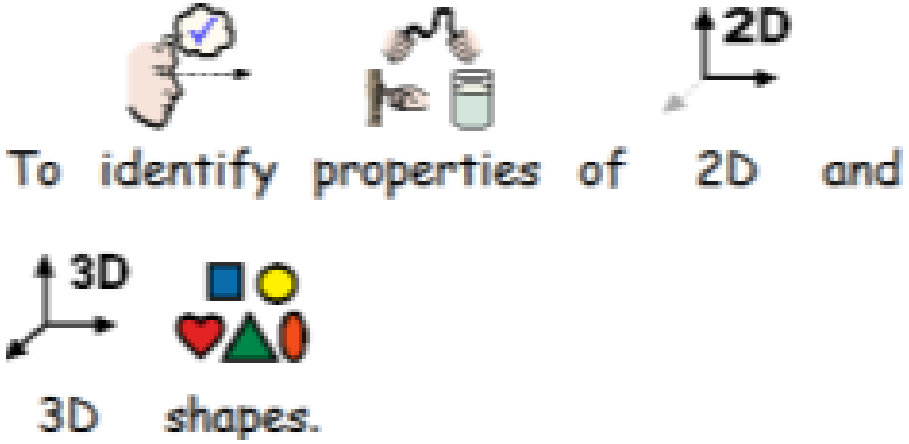

Maths Activities

How to use – Find the slides that best suit your child and help them to complete the activities. You can complete more than one activity if appropriate.

Maths Activities

2D Shape	Here are pictures of me identifying shapes in the environment.
Square 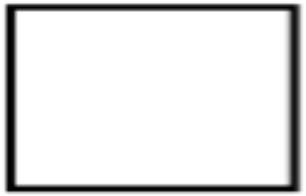	
Circle 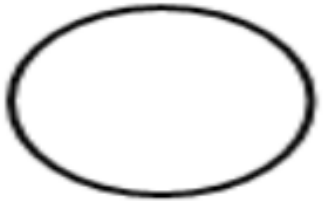	
Triangle 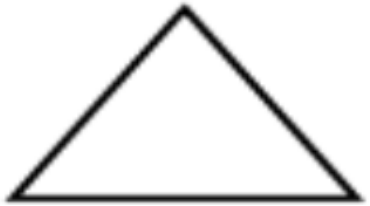	
Rectangle 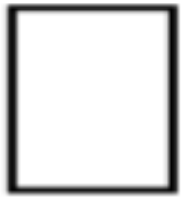	

Maths Activities

Use a tally to count the shapes you see.

Shape	Tally
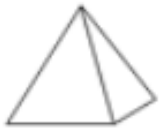	
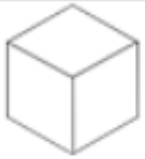	
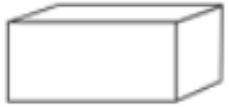	
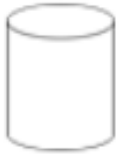	
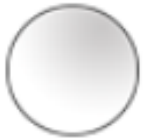	
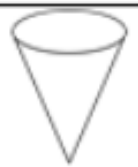	

Which shape did you see the most?

Which shape did you see the least?

Maths Activities

Shape Hunt

Use the tally to count the shapes you see.
Which shape did you see the most?
Which shape did you see the least?

Shape	卌
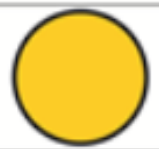	
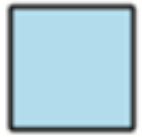	
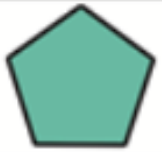	
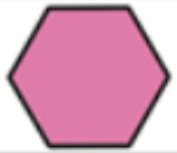	
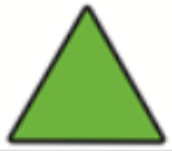	
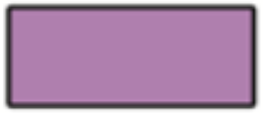	

Shape Games:

Try these shape games when you have finished!

Recognising shapes	http://www.sheppardsoftware.com/mathgames/earlymath/shapes_shoot.htm
2D and 3D Shape videos	https://www.bbc.co.uk/bitesize/topics/zjv39j6
Shape patterns	https://www.topmarks.co.uk/ordering-and-sequencing/shape-patterns
Symmetry	https://www.topmarks.co.uk/symmetry/symmetry-matching

Self-assessment

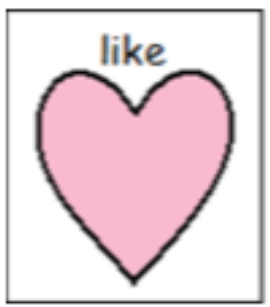

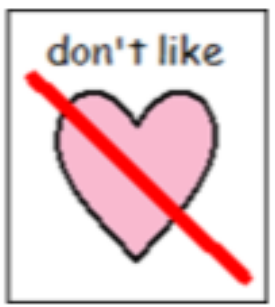

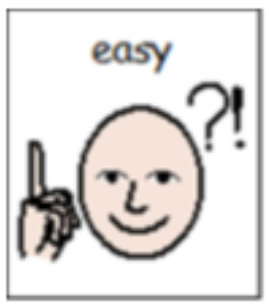

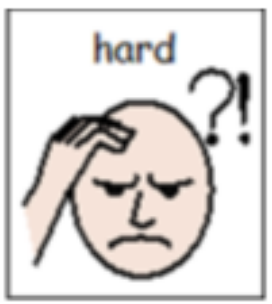

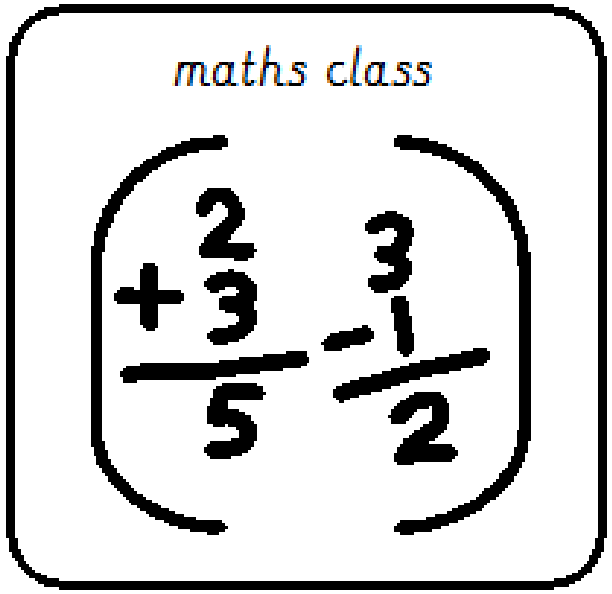

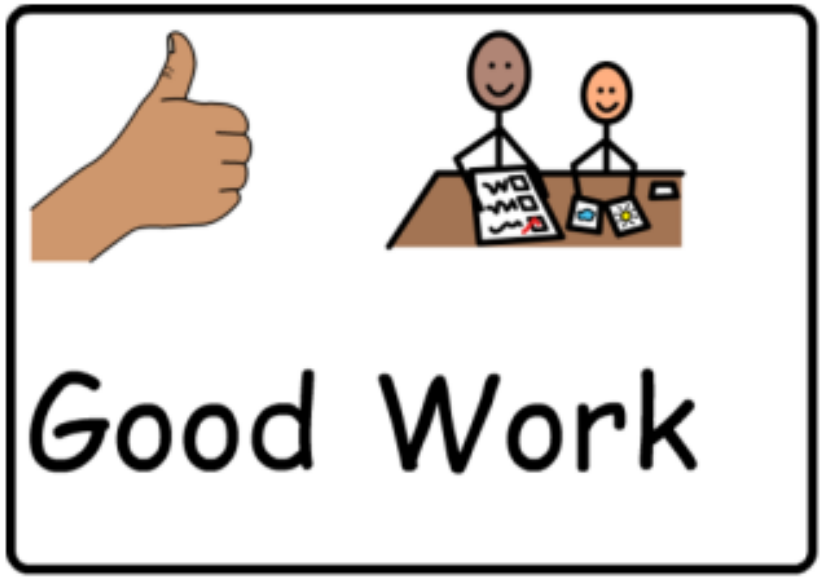

Please let us know how you did, send us a tweet on twitter!

@NorthRidgeSch