Maths

Wk. beg. 18.05.20

ASD Summer 1 Term

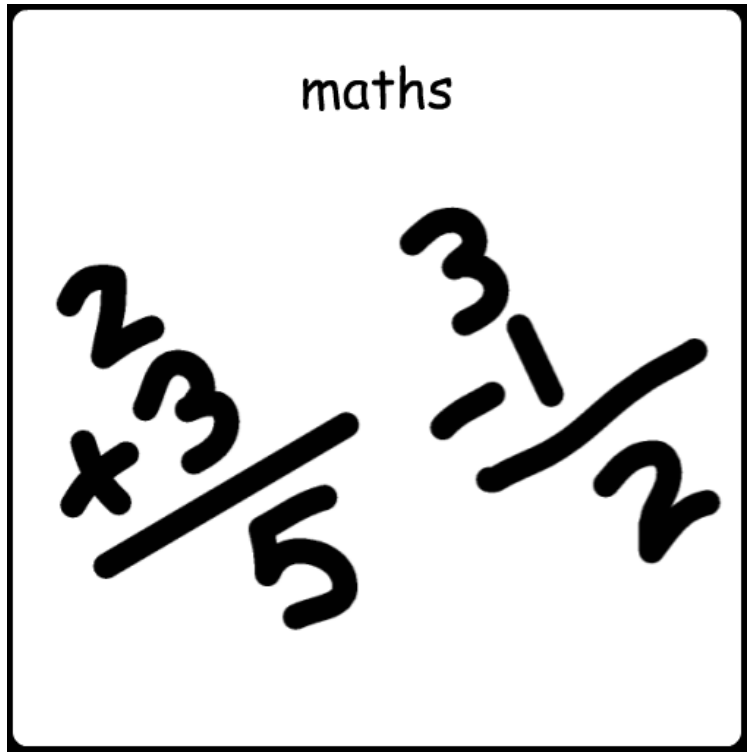

Focus: Money

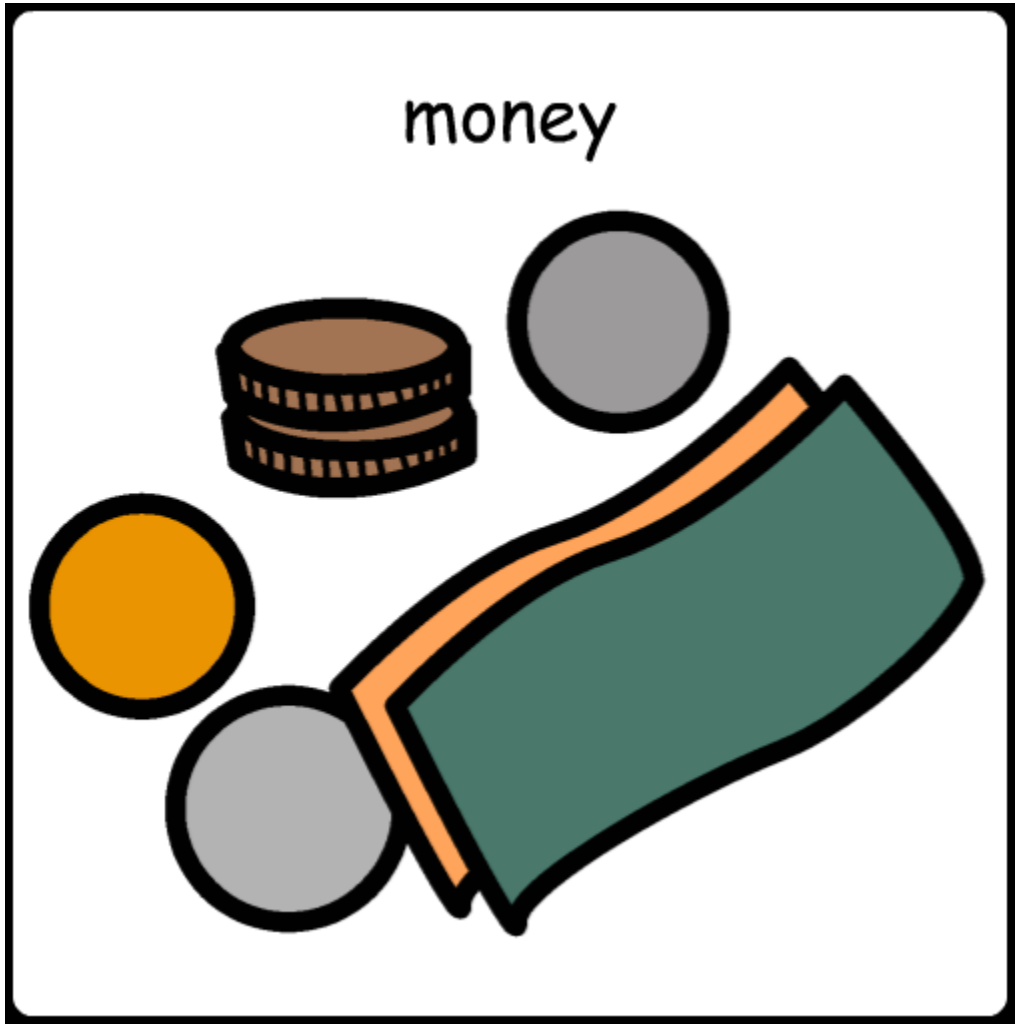

- How to use – choose the colour level of work most appropriate for your child – if you are not sure, please check with your child's teacher when they contact you.

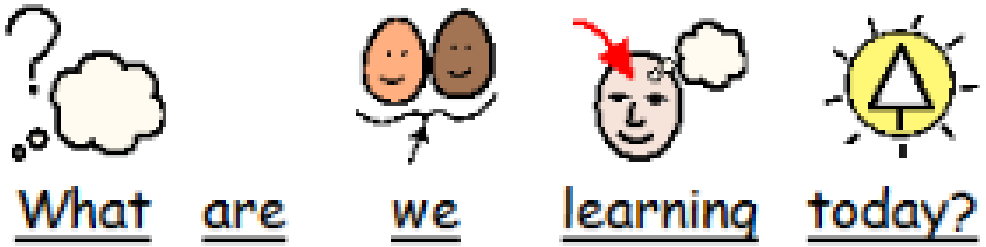

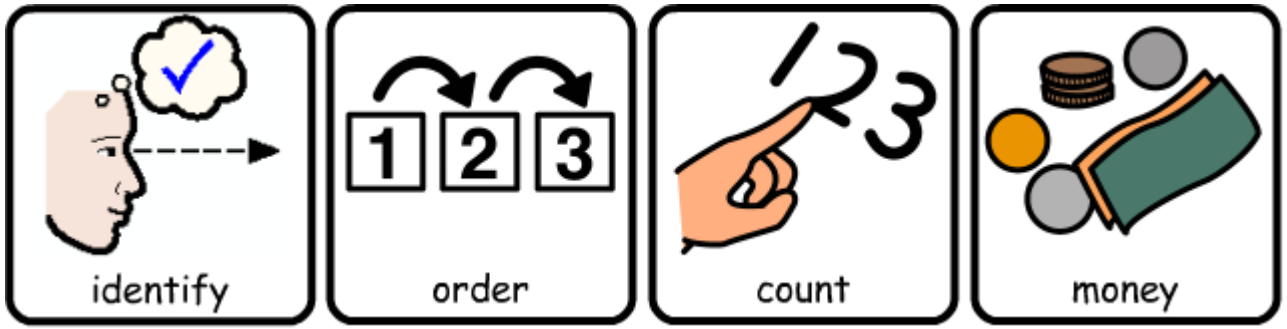

To identify, order and count different amounts of money

Key words:

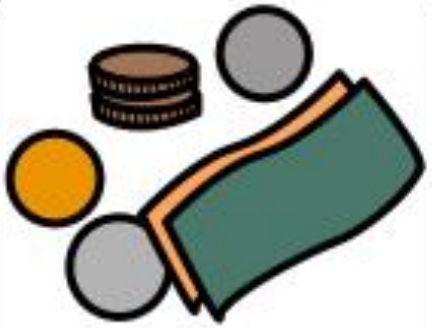

money

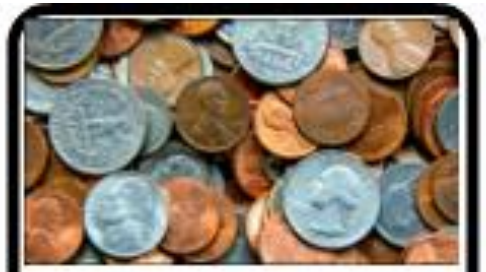

coins

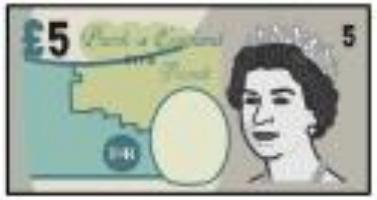

note

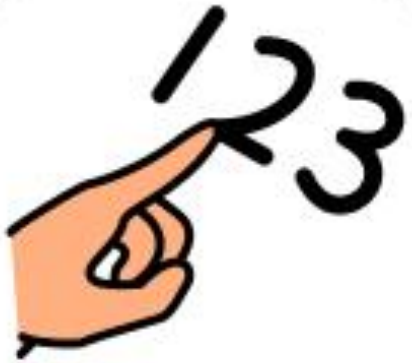

count

Starter

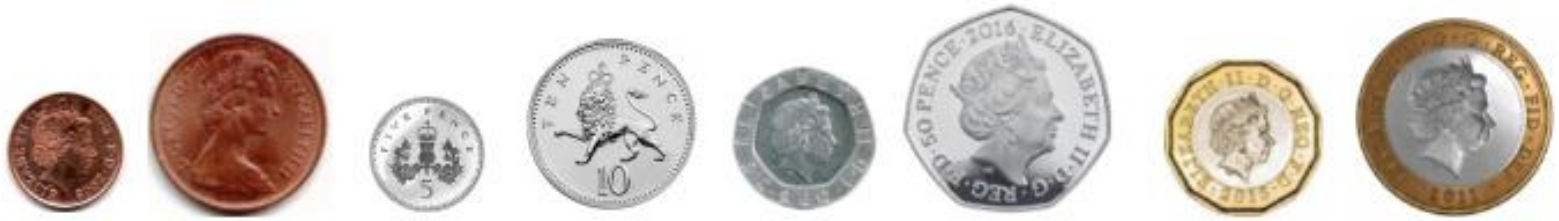

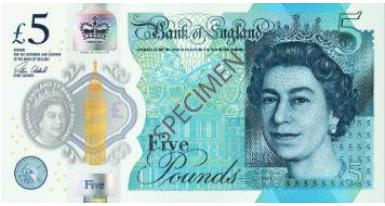

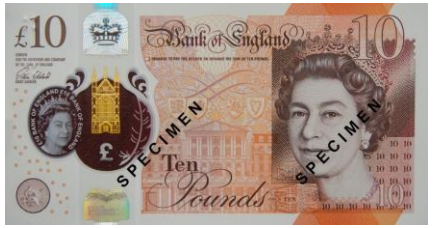

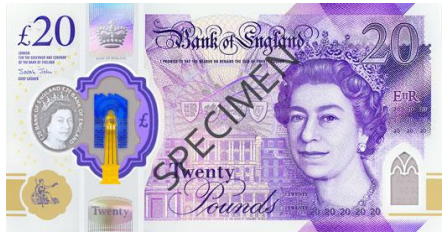

Coin recap – can you name each coin and note?

Can you order the coins from smallest to largest?

https://www.topmarks.co.uk/money/coins-game

How much money can you see? Can you count the coins and use numicon to choose the correct amount?

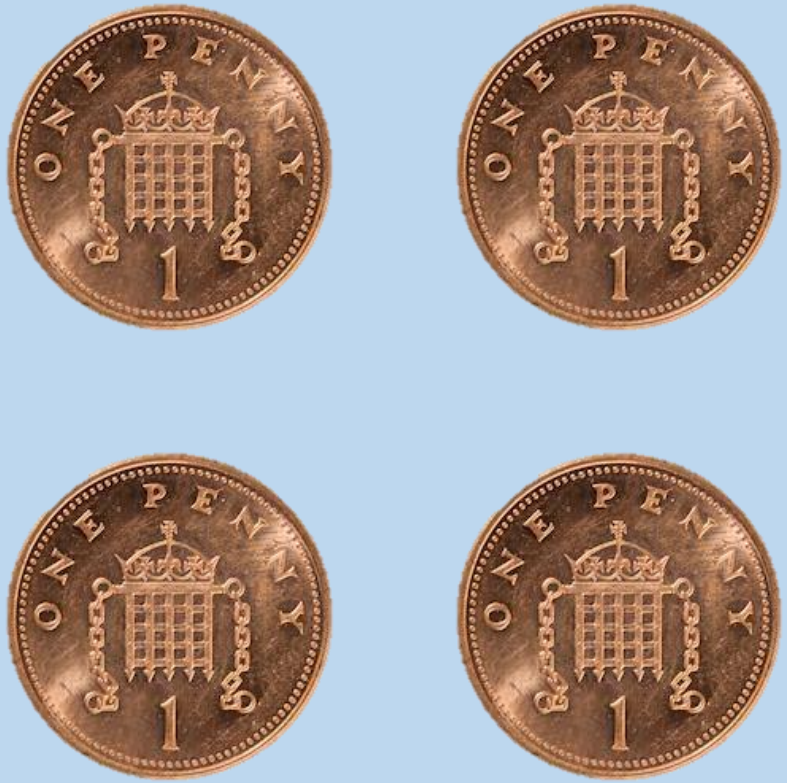

4p 3p

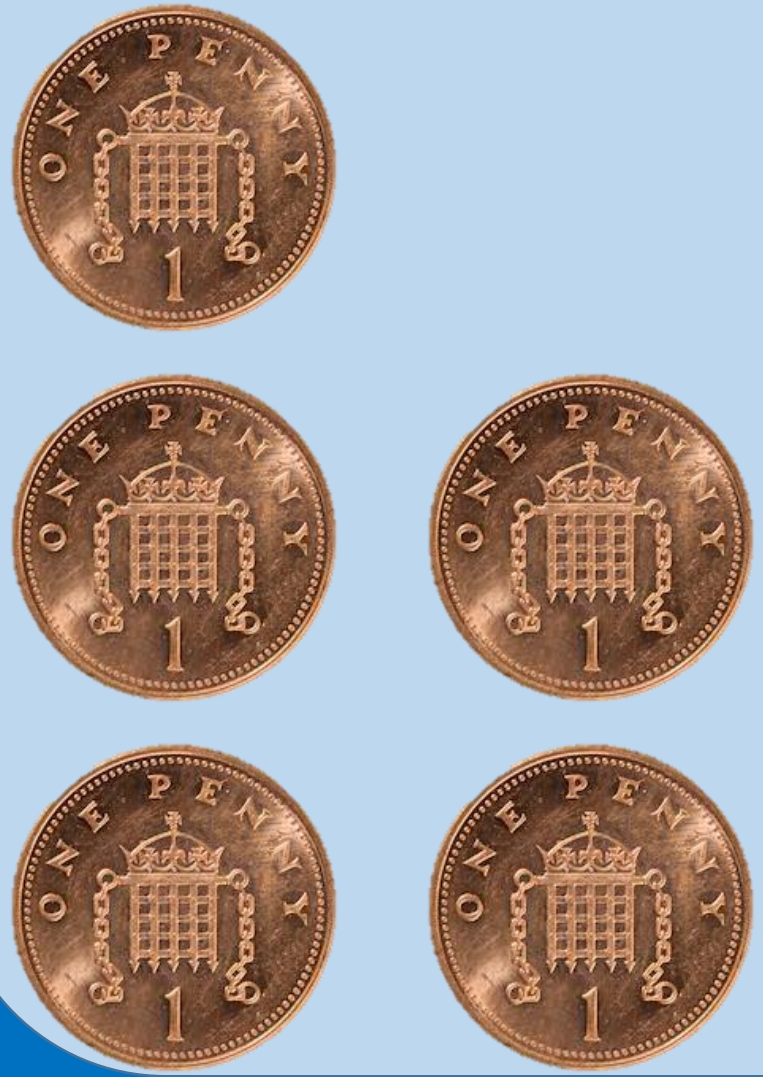

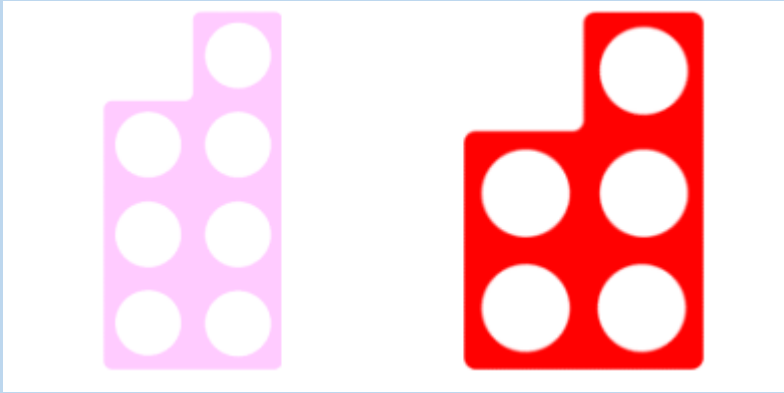

7p 5p

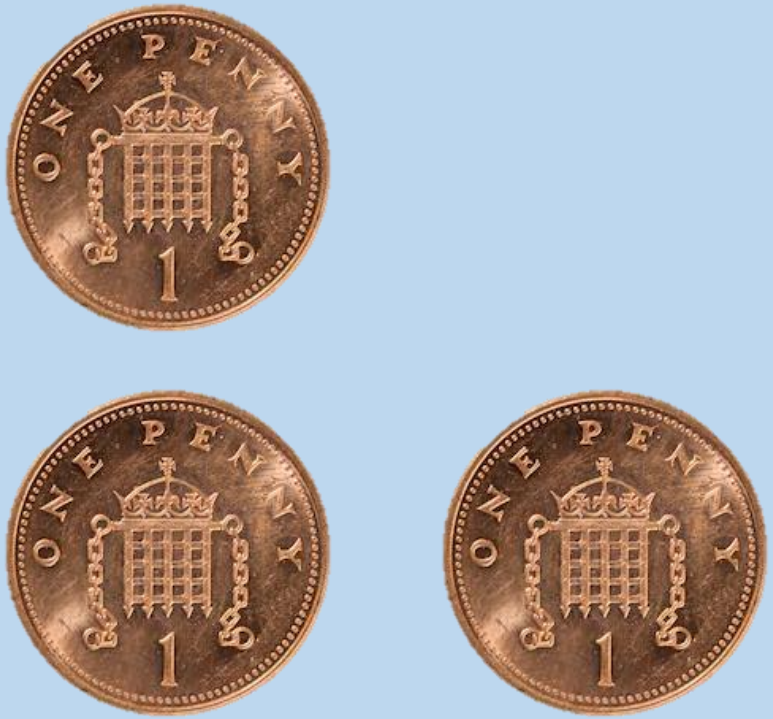

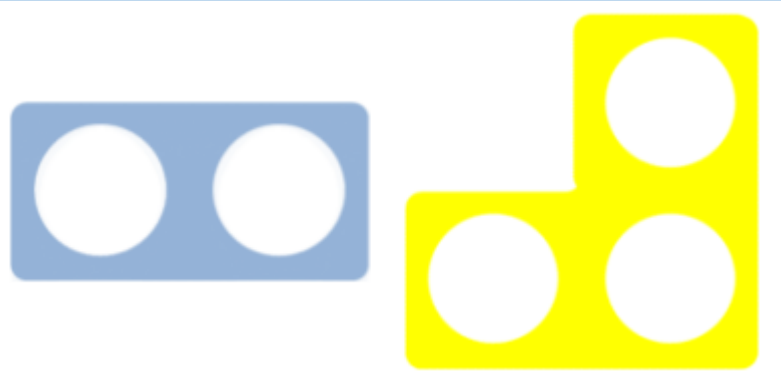

2p 3p

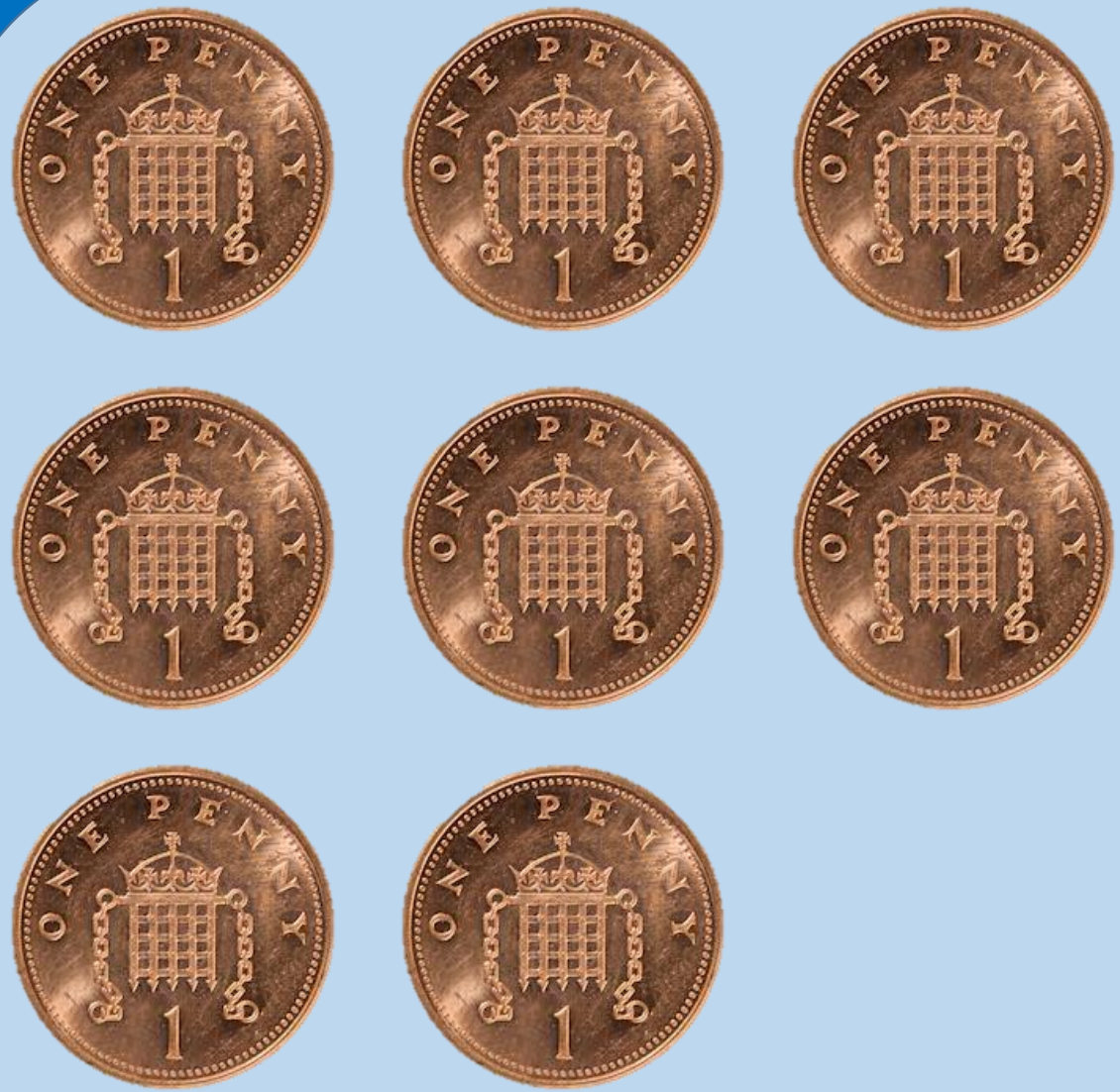

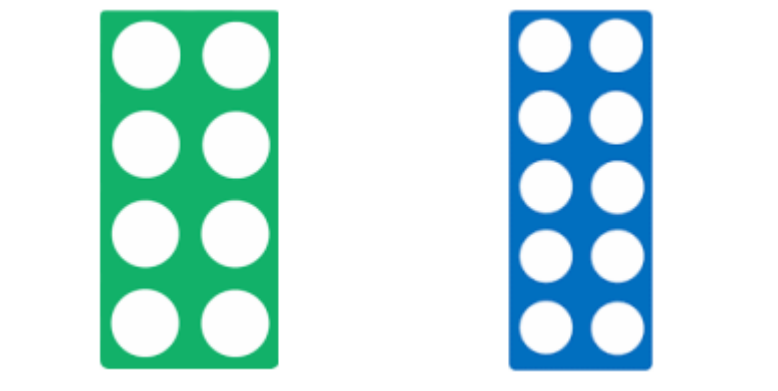

8p 10p

Parents/carers: Give your child a handful of 1p coins and ask them to count out the following amounts:

5p

2p

9p

10p

7p

Top Marks Game:

https://www.topmarks.co.uk/money/toy-shop-money

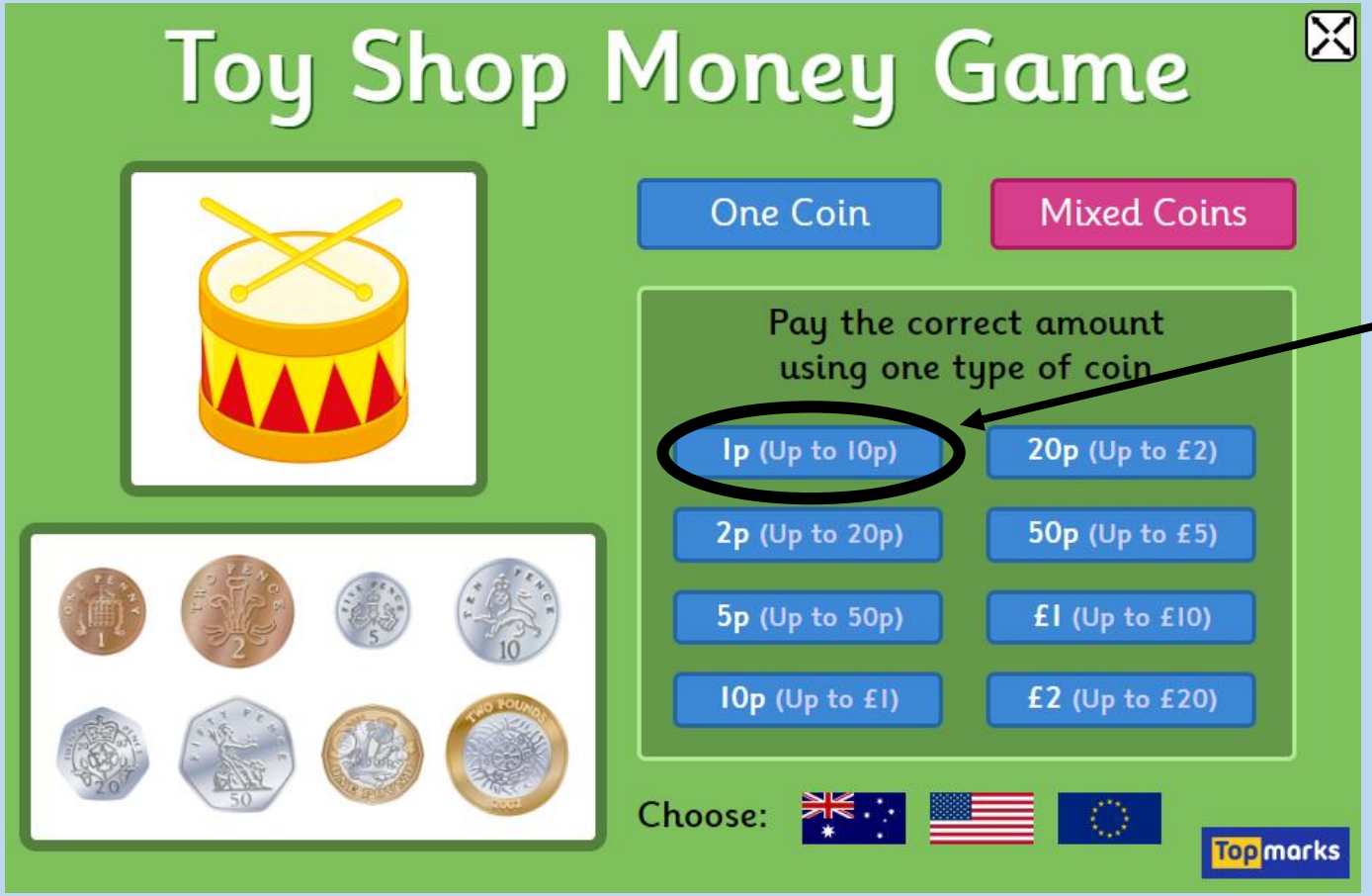

How much money can you see? Can you count the coins?
Remember to count the 2p coins by tapping them twice.

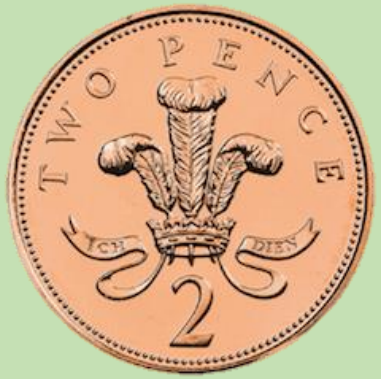

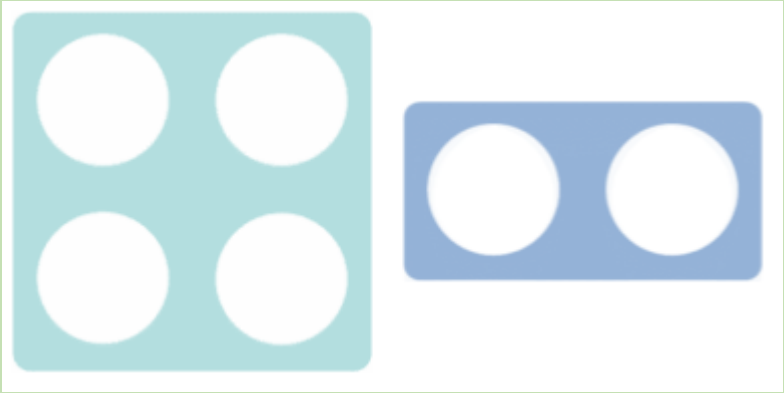

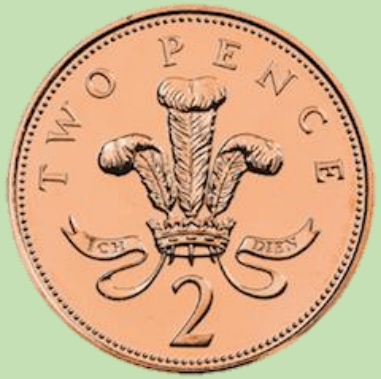

4p 2p

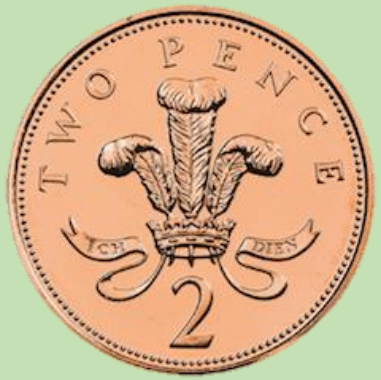

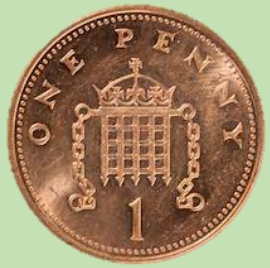

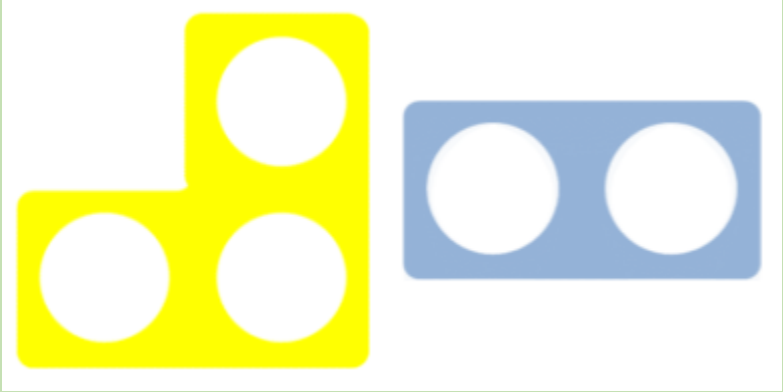

3p 2p

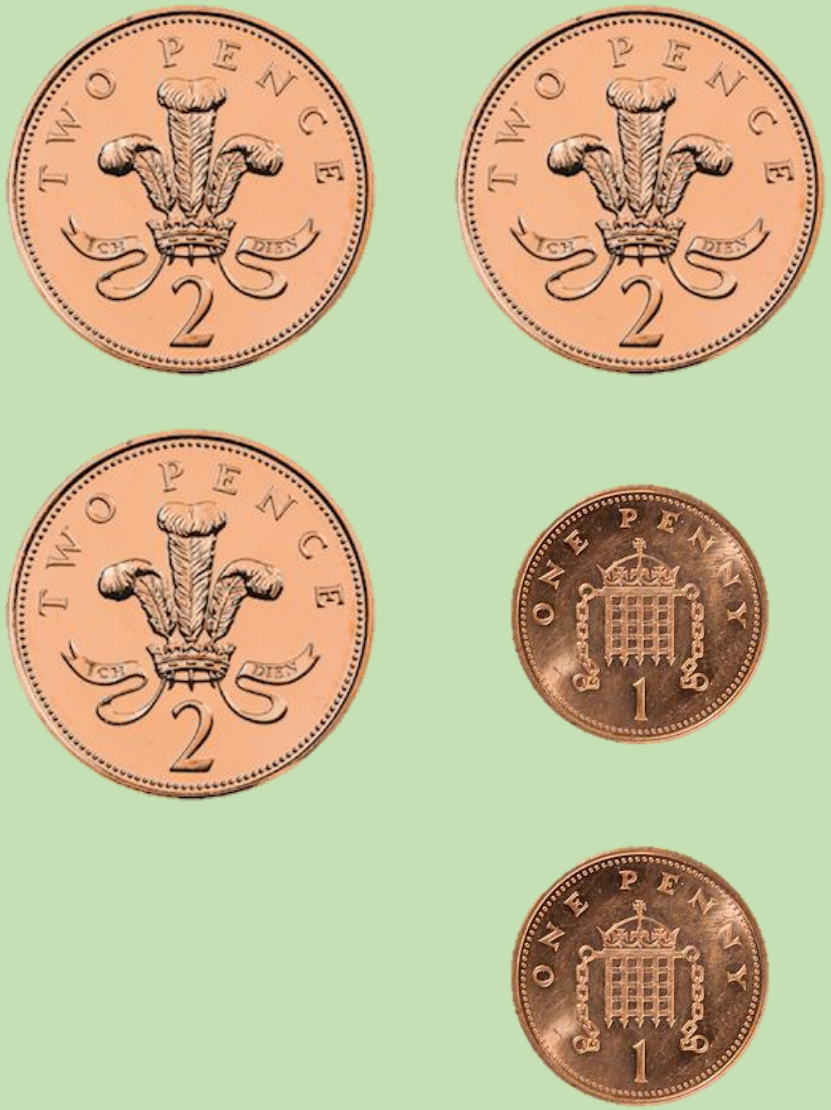

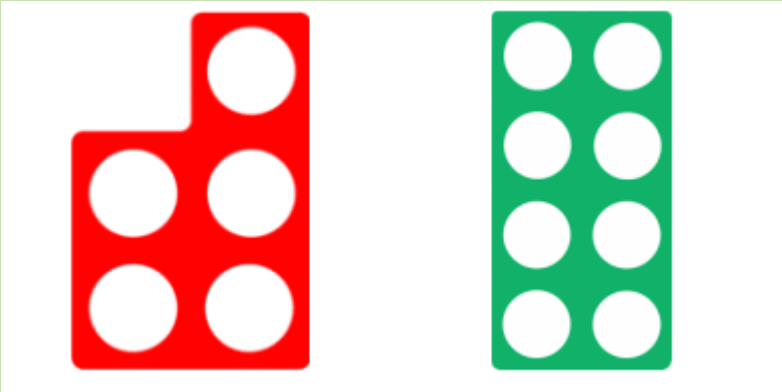

3p 2p

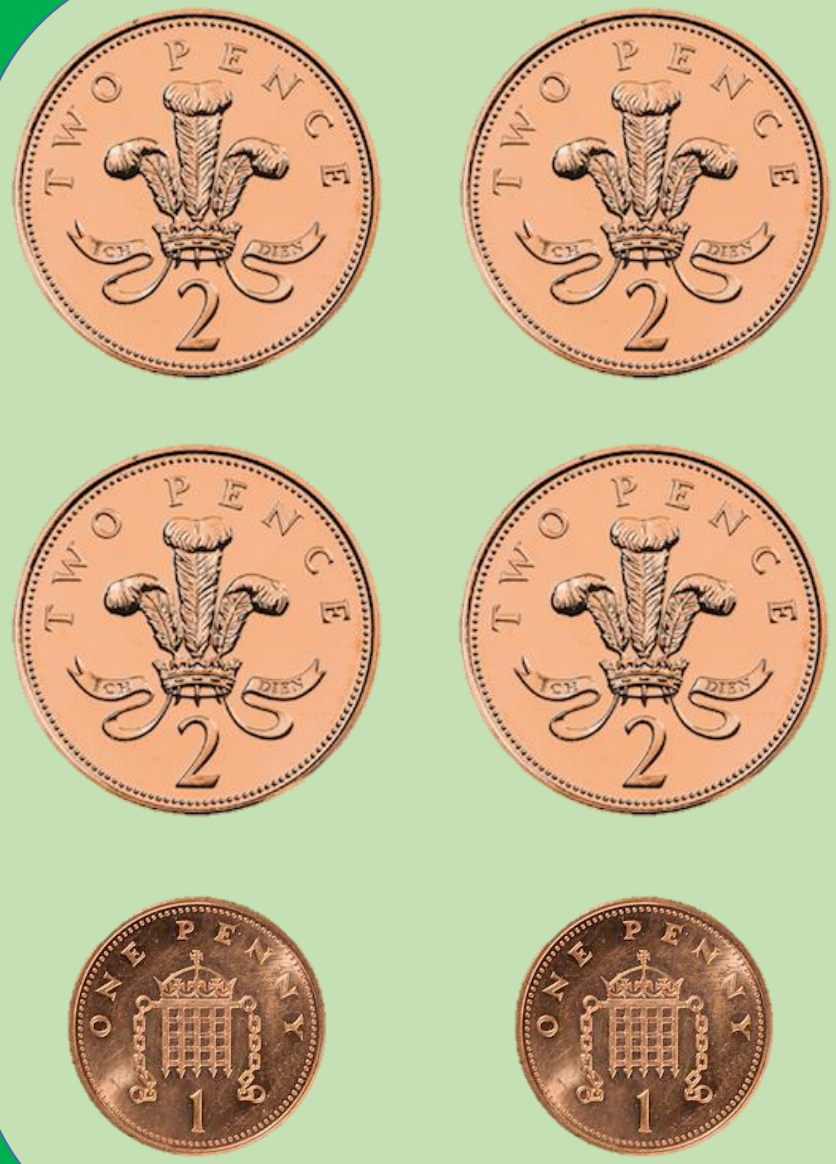

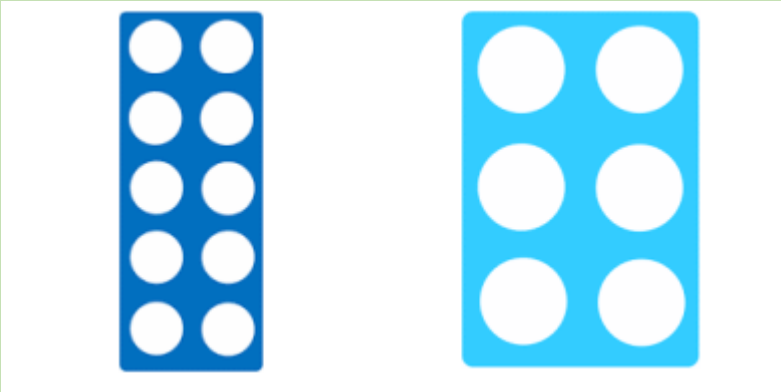

10p 6p

Parents/carers: Give your child a handful of 1p and 2p coins and ask them to count out the following amounts:

15p

9p

14p

8p

12p

Top Marks Game:

https://www.topmarks.co.uk/money/toy-shop-money

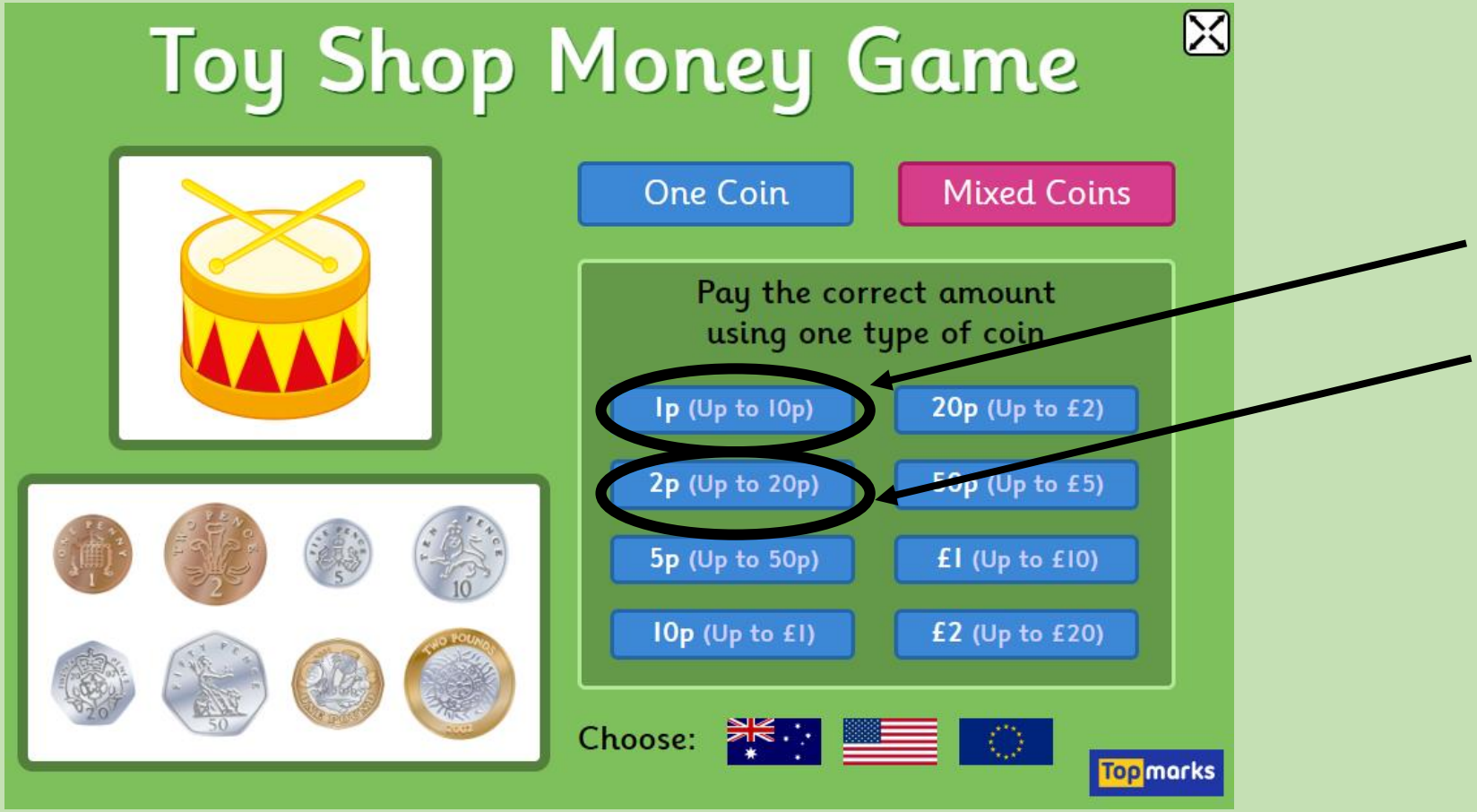

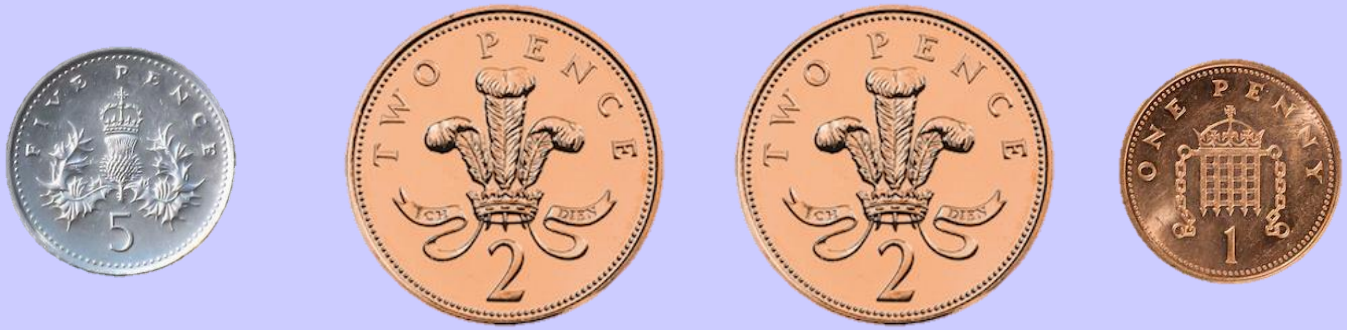

How much money can you see? Can you count the coins? Remember to count each coin according to it's value. You can tap the coins to help you.

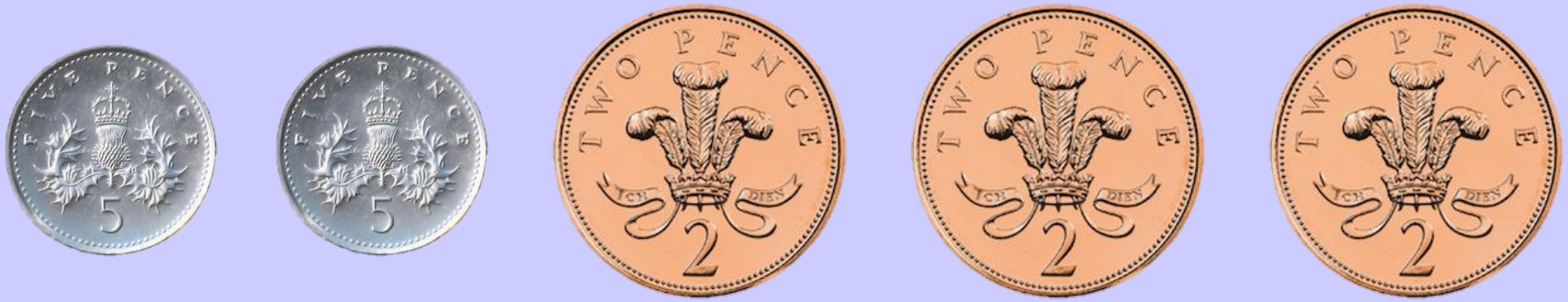

How much money can you see? Can you count the coins? Remember to count each coin according to it's value. You can tap the coins to help you.

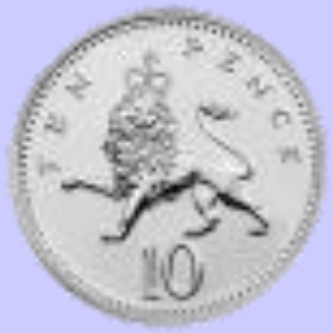

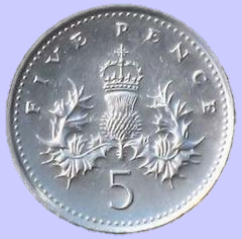

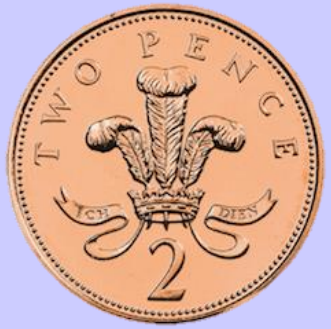

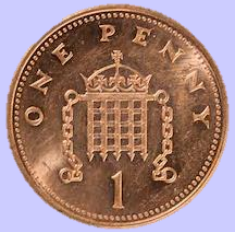

How much money can you see? Can you count the coins? Remember to count each coin according to it's value. You can tap the coins to help you.

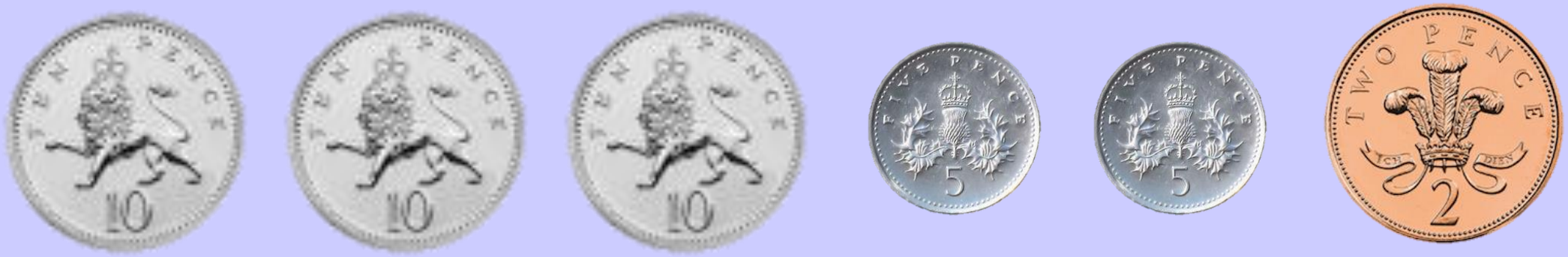

How much money can you see? Can you count the coins? Remember to count each coin according to it's value. You can tap the coins to help you.

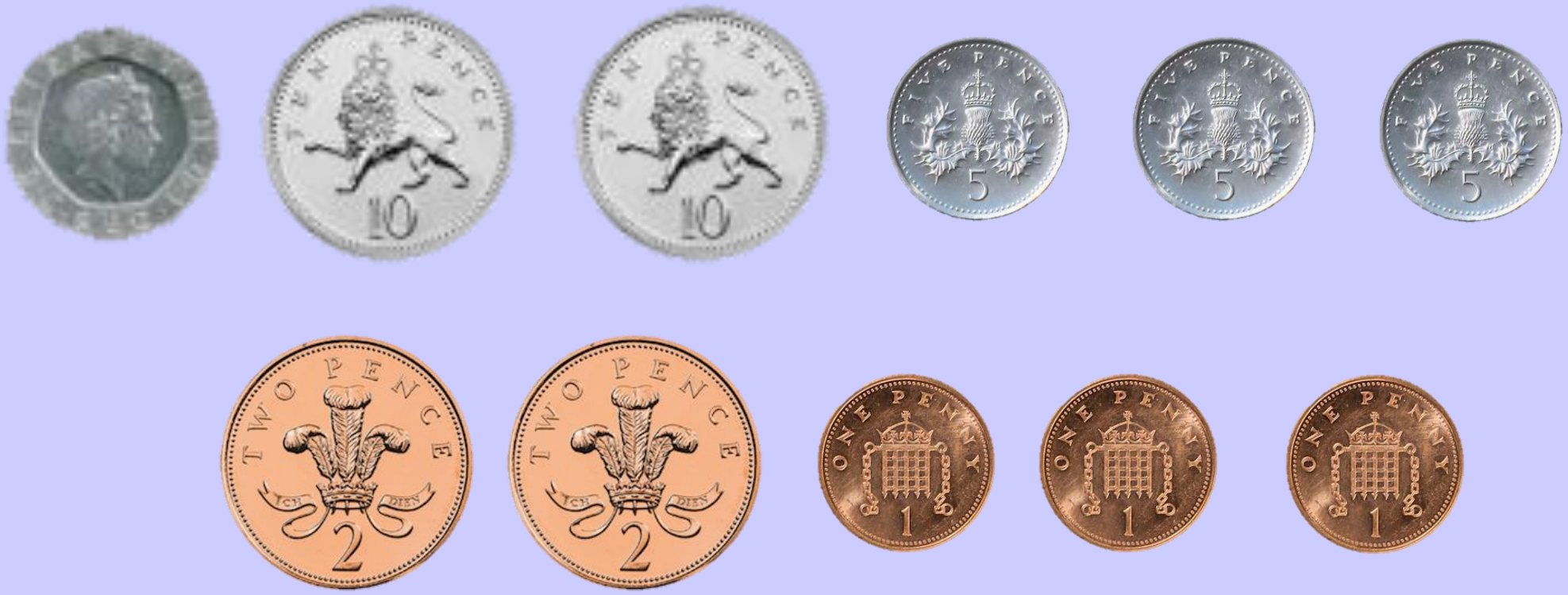

How much money can you see? Can you count the coins? Remember to count each coin according to it's value. You can tap the coins to help you.

Parents/carers: Give your child a handful of coins and ask them to count out the following amounts:

25p

29p

34p

18p

22p

Top Marks Game:

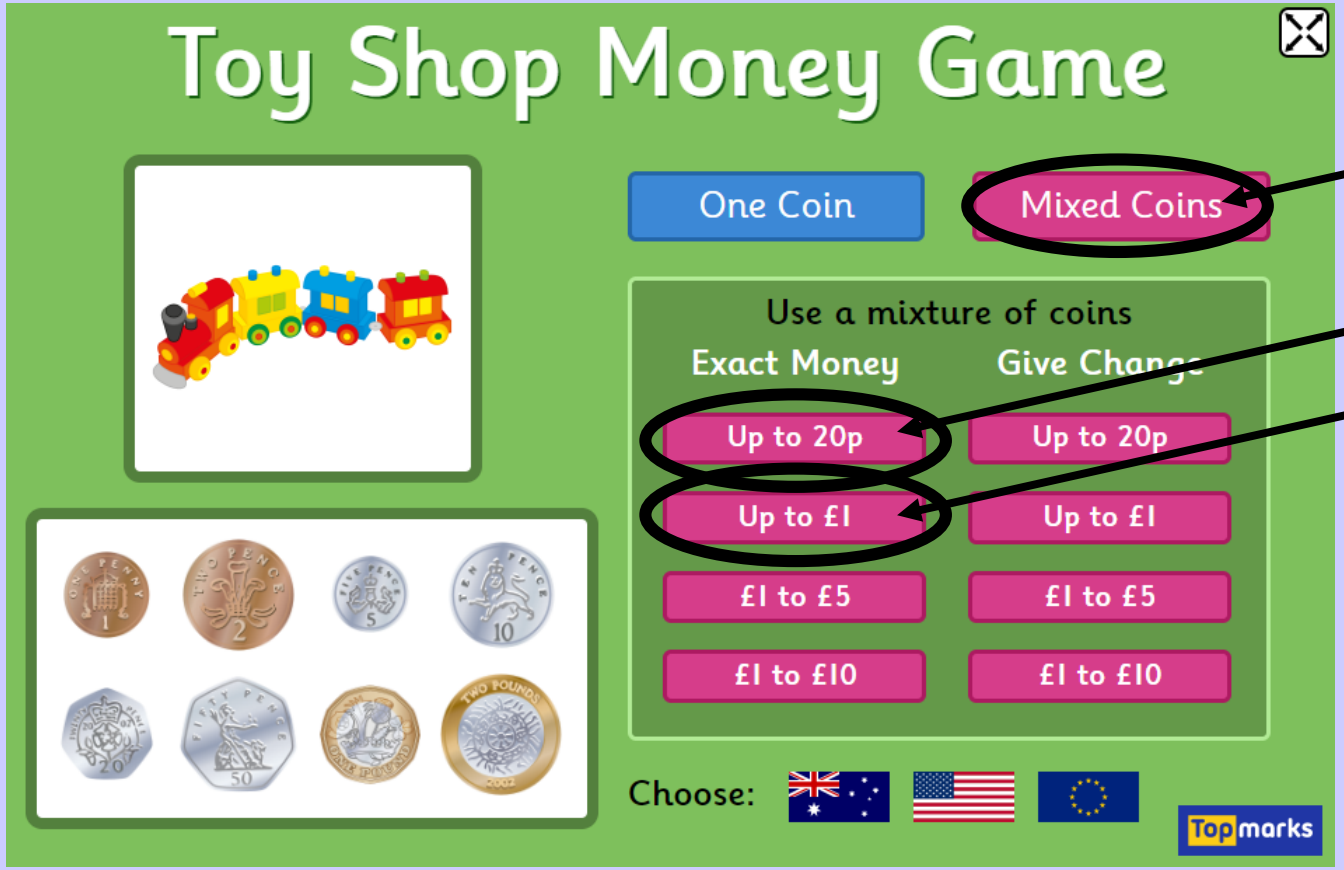

https://www.topmarks.co.uk/money/toy-shop-money

Can you count the amounts of money?

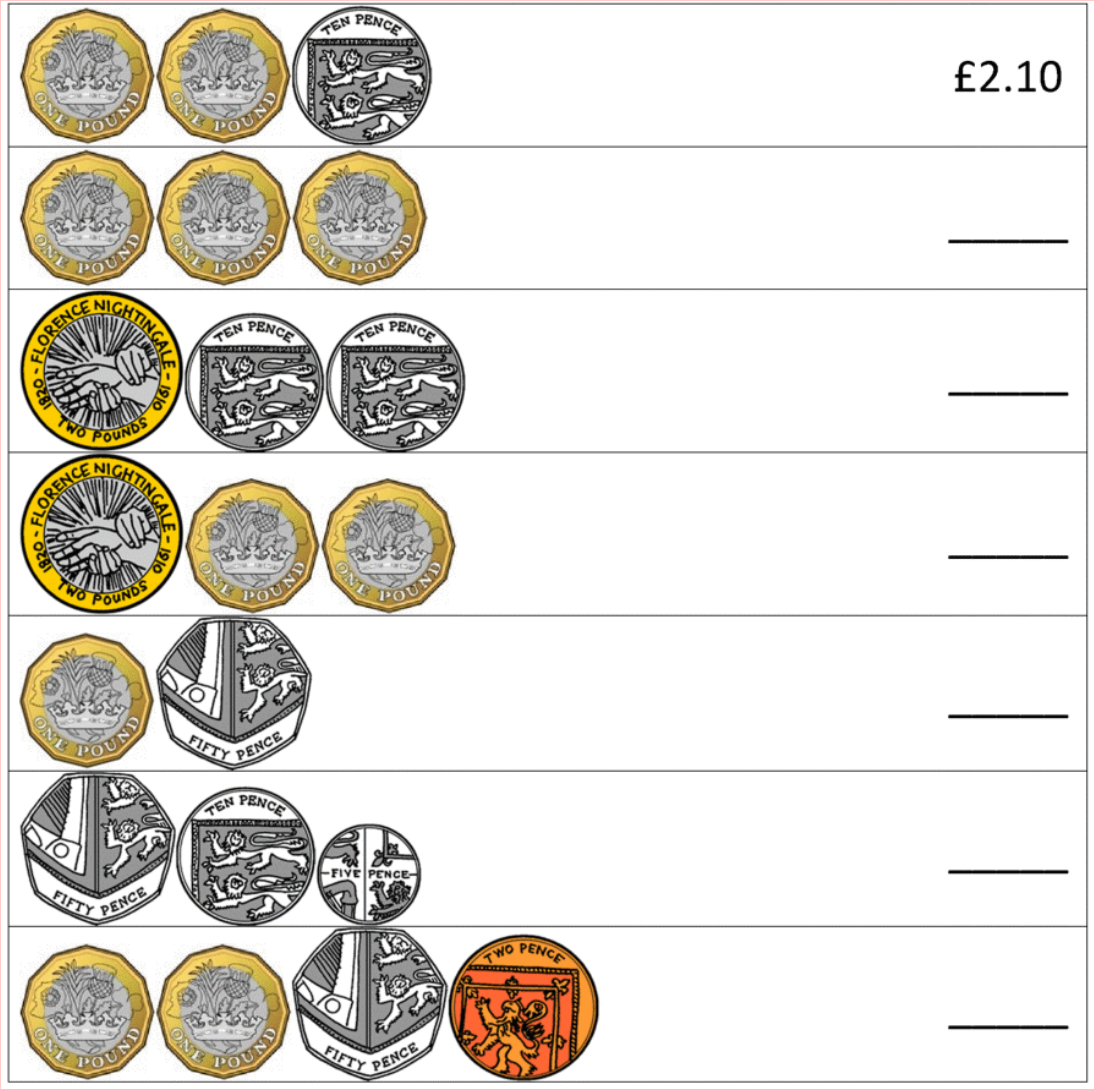

Can you count the amounts of money?

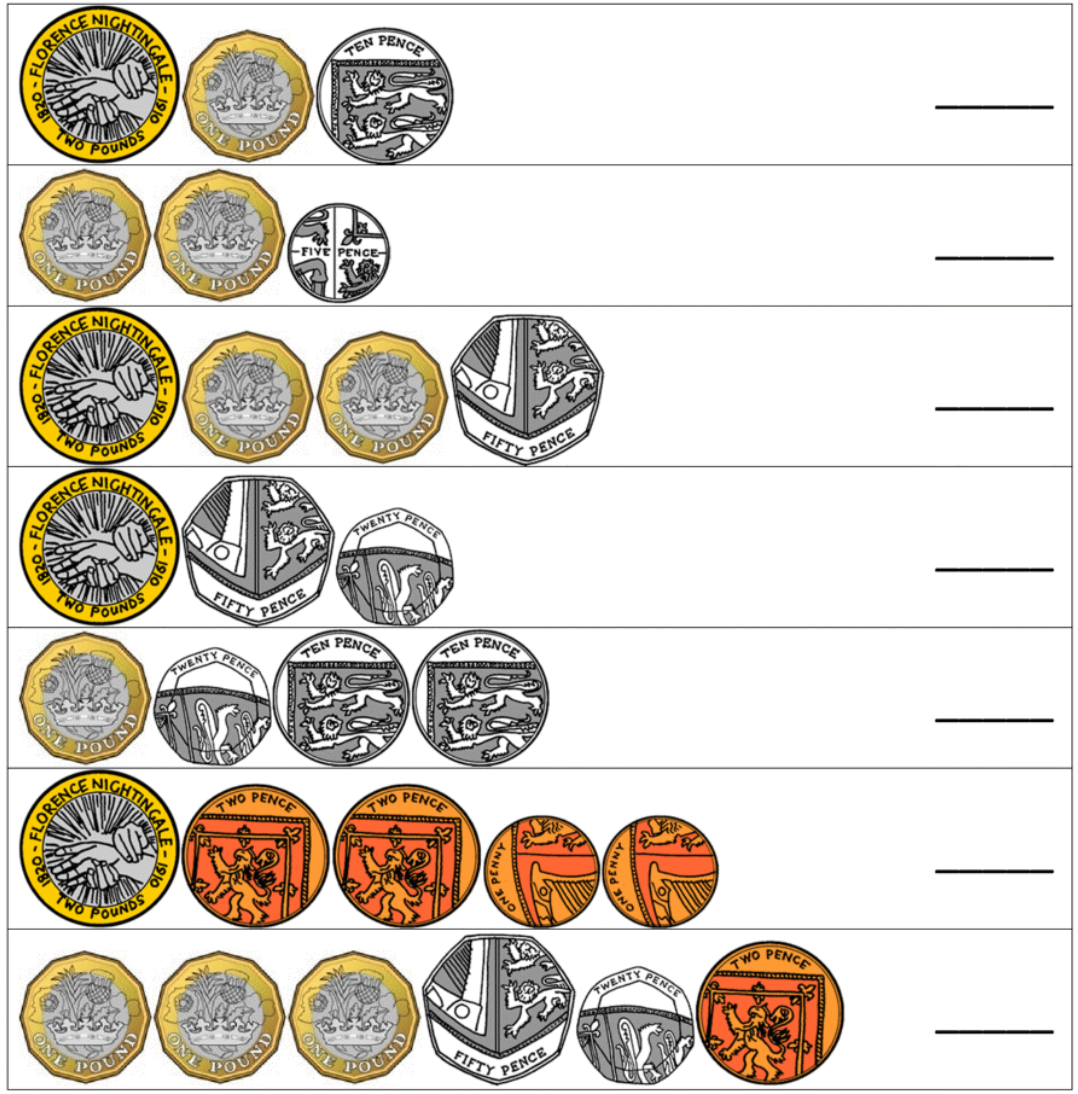

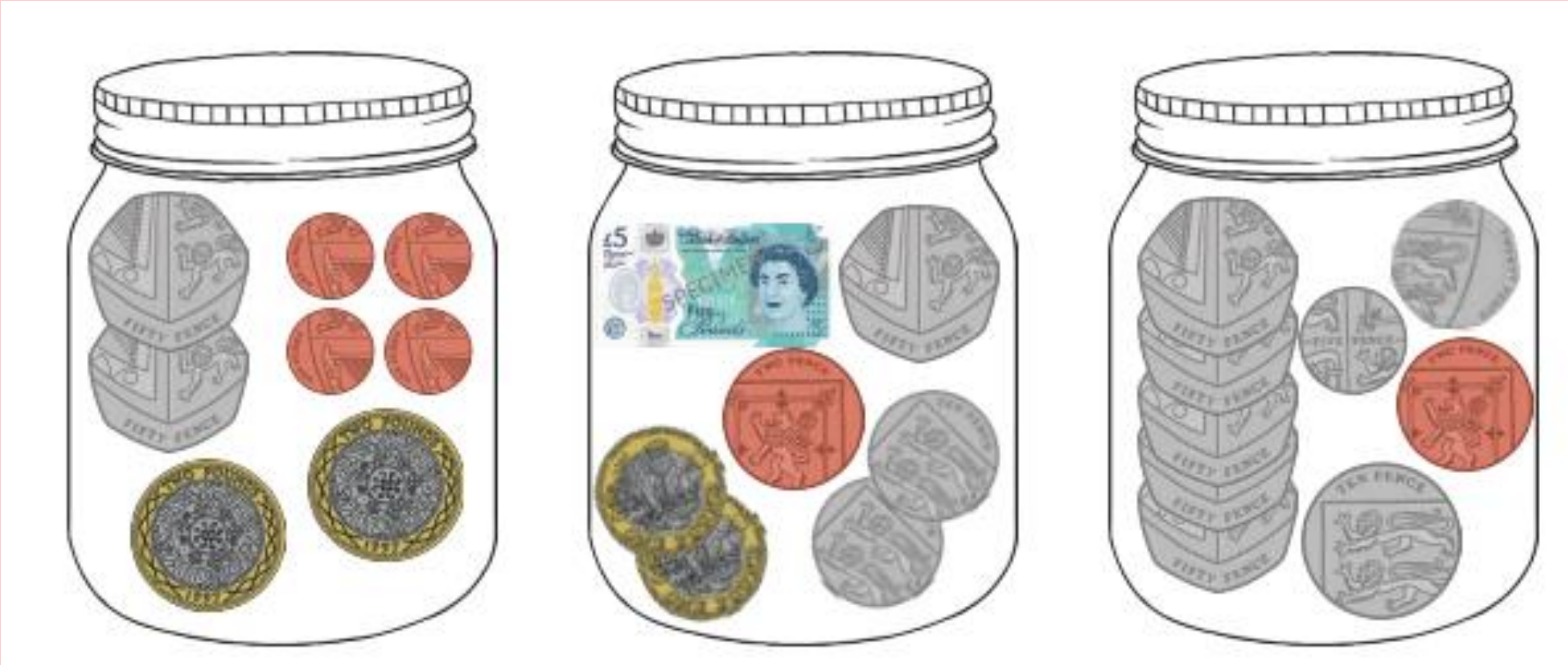

Can you count the amounts of money?

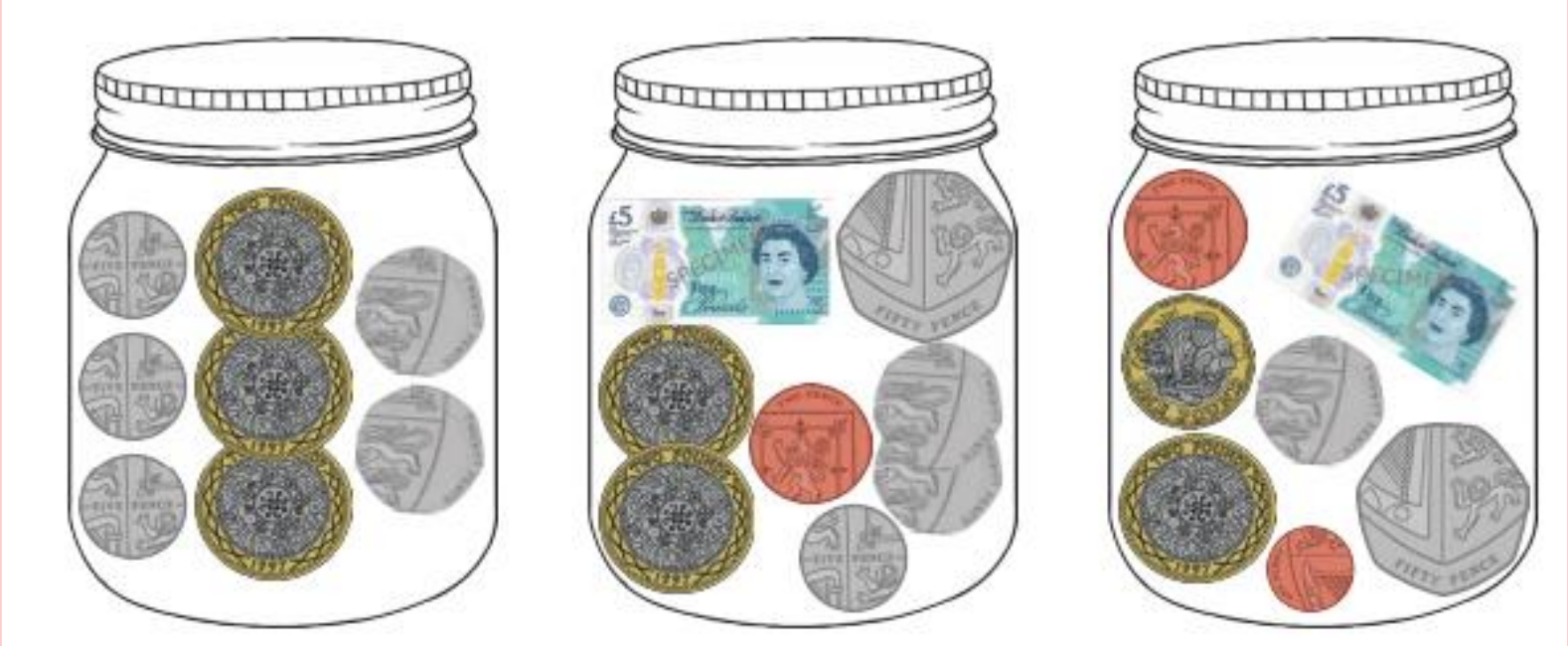

Can you count the amounts of money?

Can you write the coins and notes needed to make these amounts?

£5.34	£7.85
£8.92	£13.76
£10.33	£25.53
£5.09	£15.62
£6.29	£16.54

Top Marks Game:

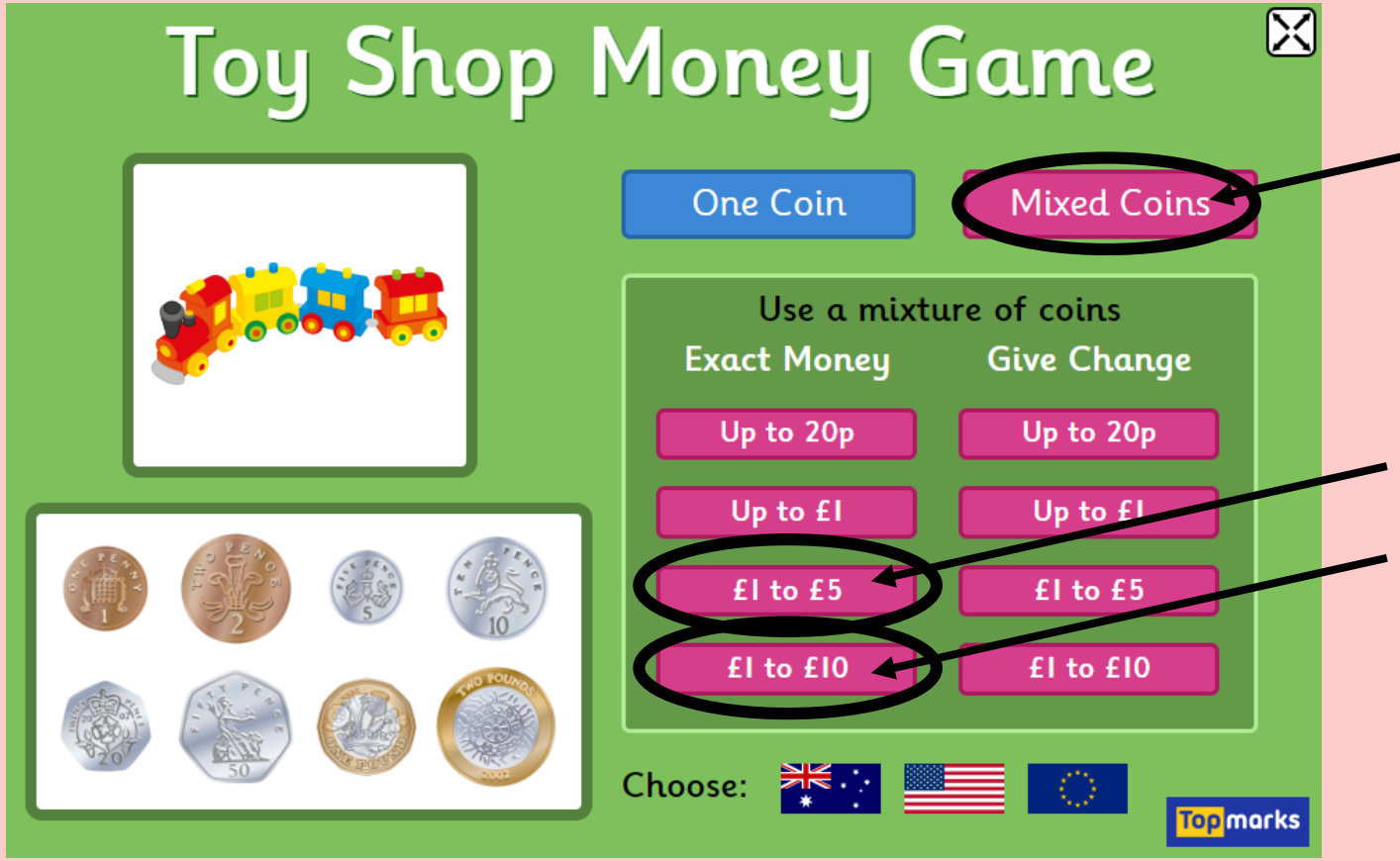

https://www.topmarks.co.uk/money/toy-shop-money

Self-assessment

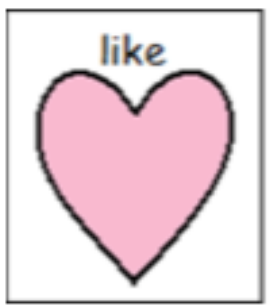

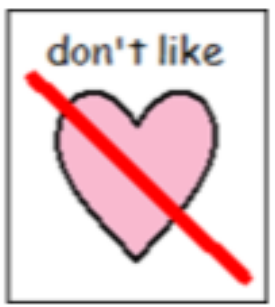

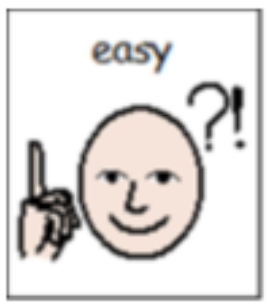

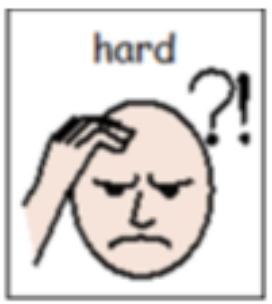

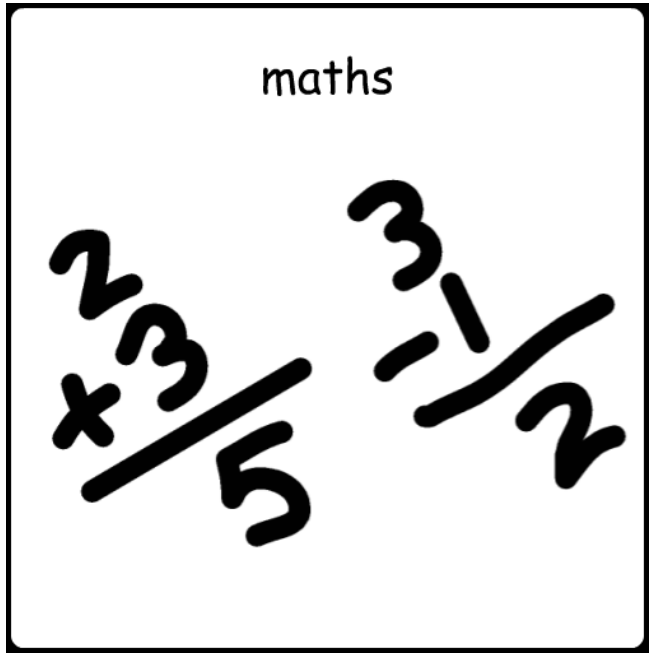

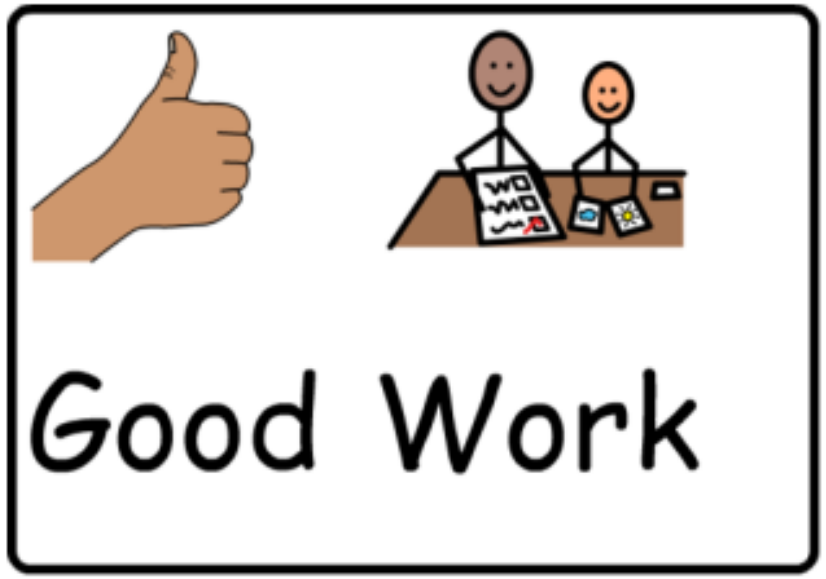

Please let us know how you did, send us a tweet @NorthRidgeSch

You can also email pictures to: homelearning@northridge.manchester.sch.uk