Time

Class Hudson

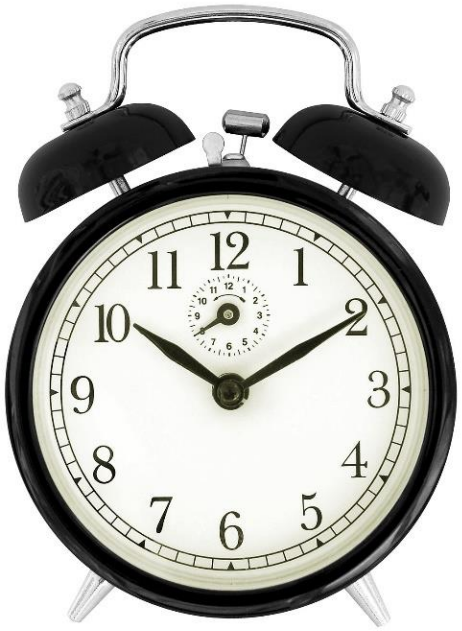

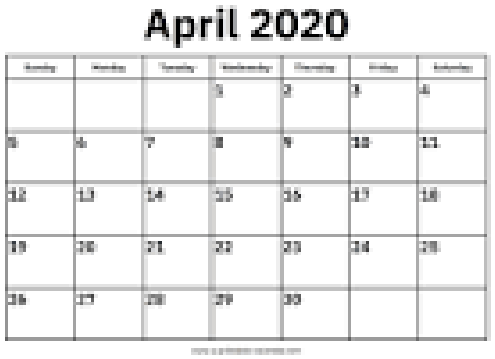

Learning objective:

To revise knowledge of time and sequencing.

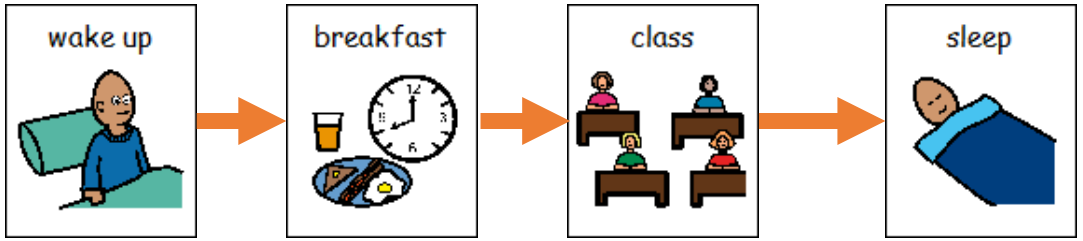

Please write your name, date and learning objective at the top of a piece of paper.

Learning Objective

"To revise knowledge of time and sequencing"

Please write your answers on this piece of paper.

Please complete the work for your usual group, red, green, purple or blue
Your groups for Maths, English and Science are listed in your home learning pack.

Starter

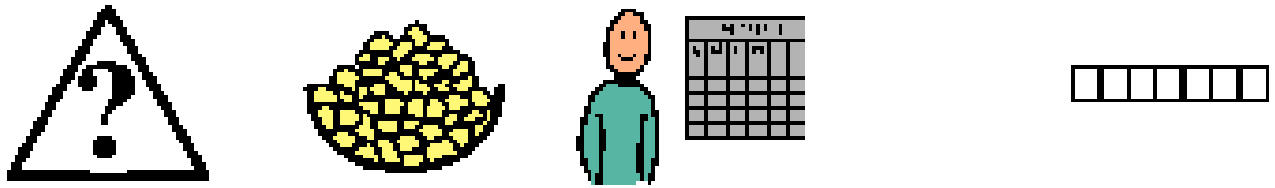

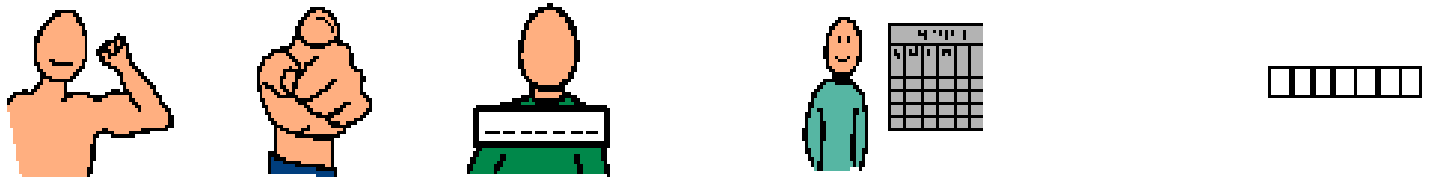

How many days in a week?

Can you name the days of the week?

7

Monday
Tuesday
Wednesday
Thursday
Friday
Saturday
Sunday

Check your spelling ☺

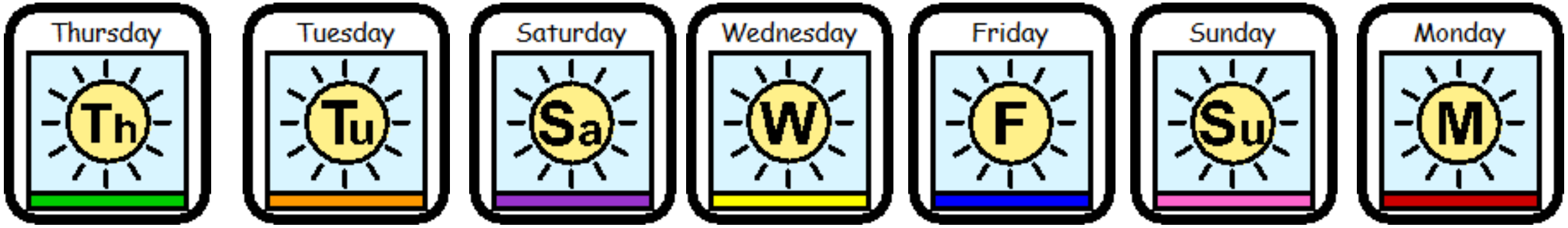

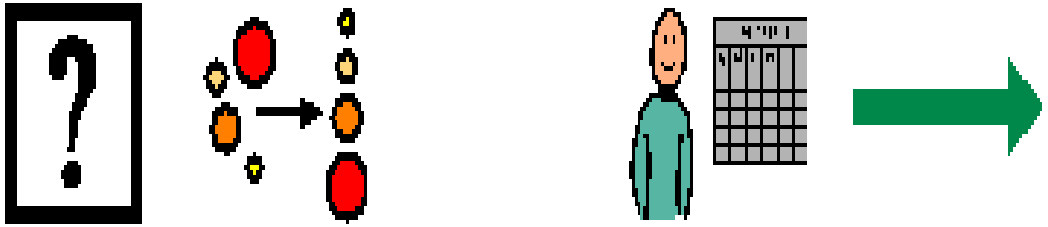

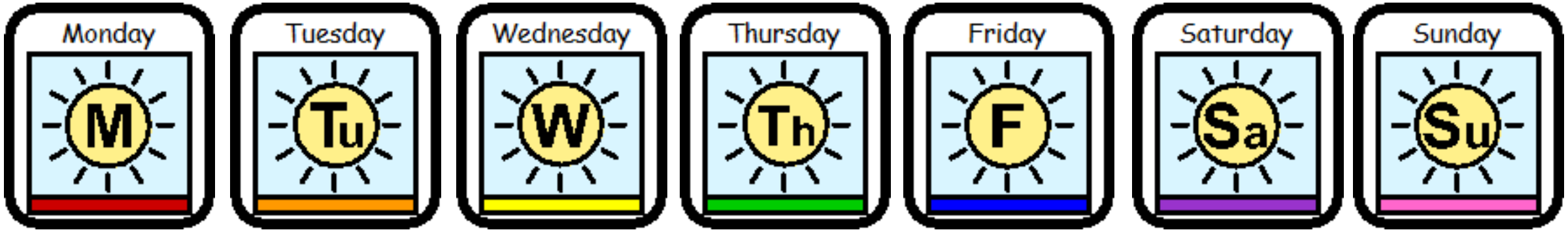

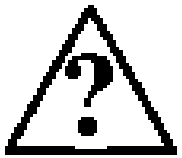

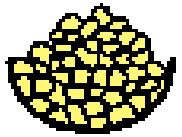

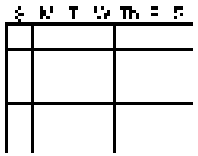

What order do the days go in?

20__

How many months in a year?

12

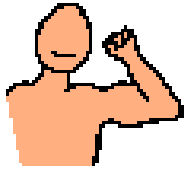
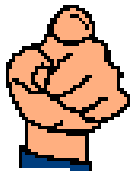
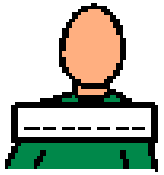
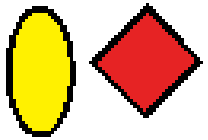
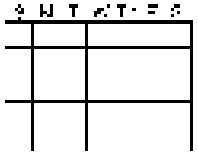

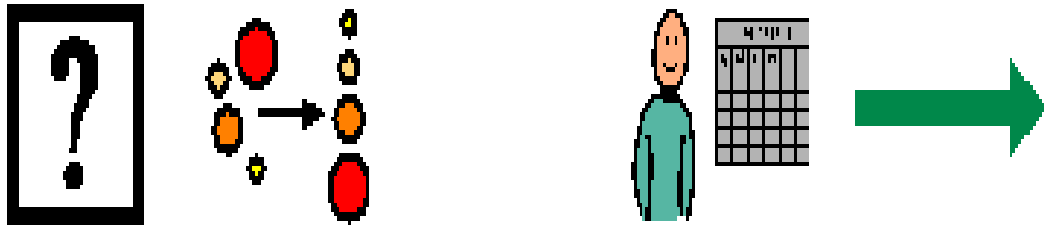

Can you name the different months?

January
February
March
April
May
June

July
August
September
October
November
December

Check your spelling ☺

What order do the Months go in?

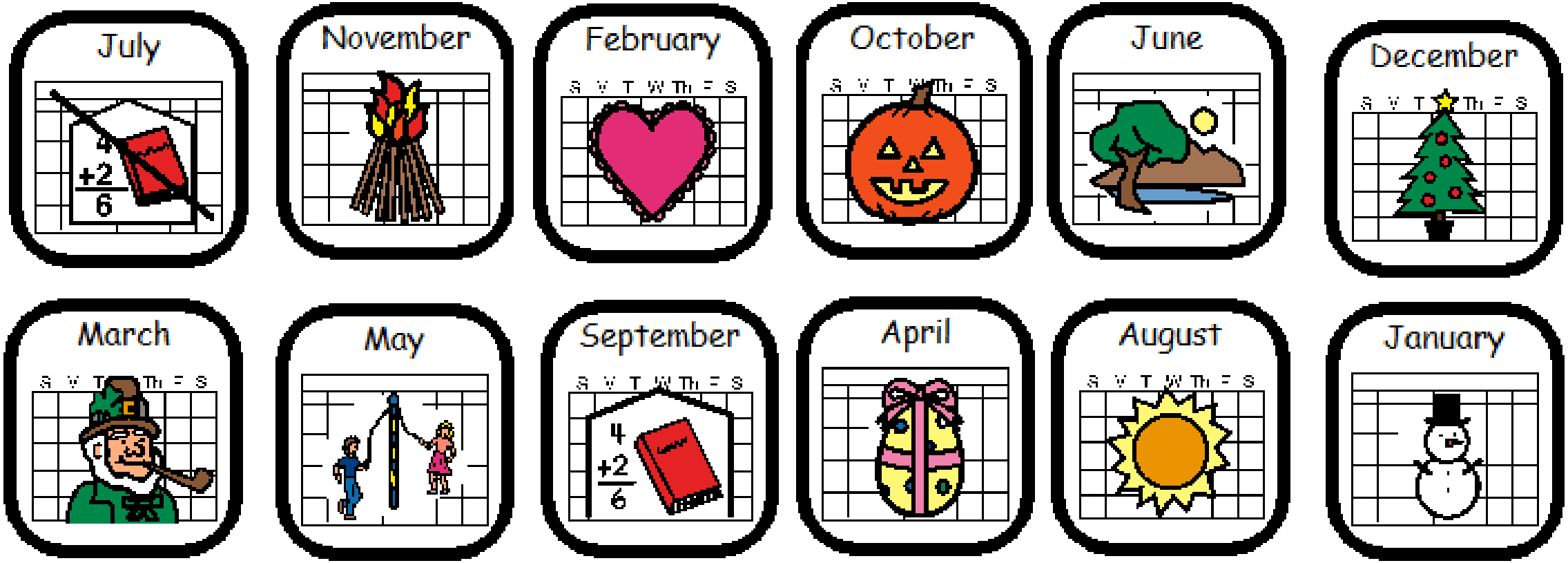

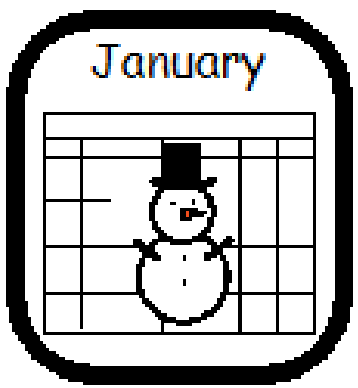
January

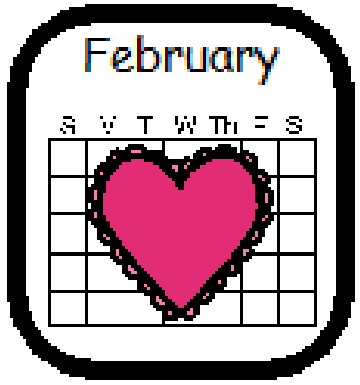

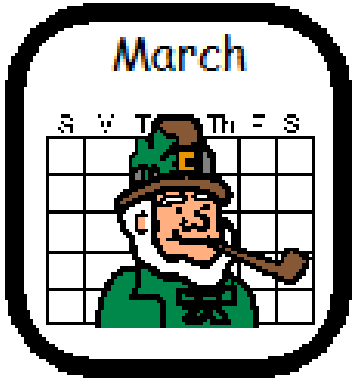

February
S V T W Th F S

March
S V T Th F S

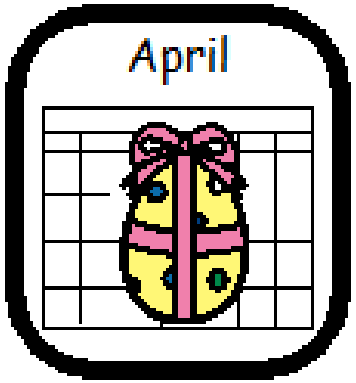
April

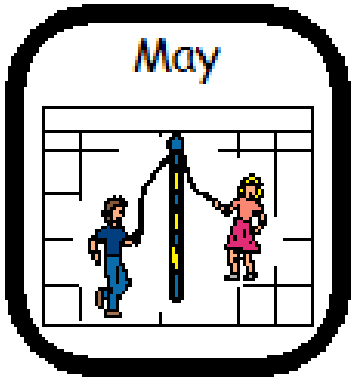
May

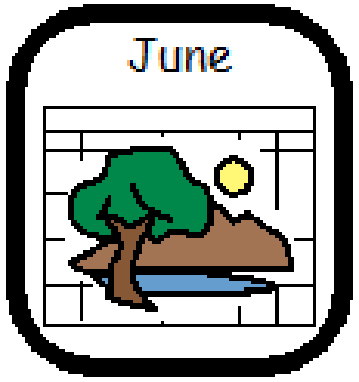
June

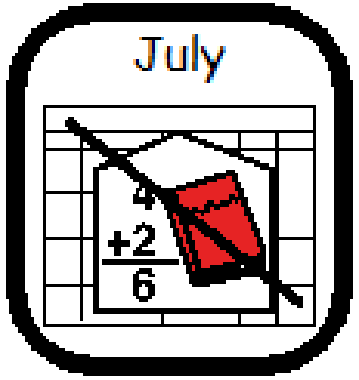

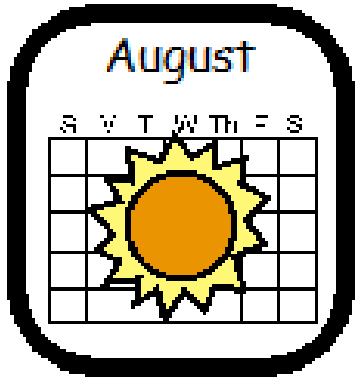

July
4
+2
6

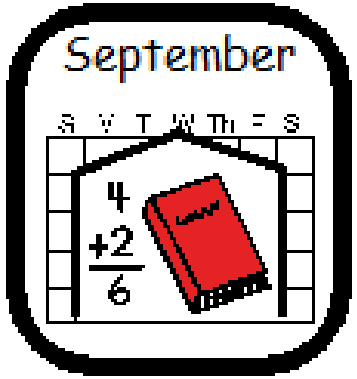

August
S V T W Th F S

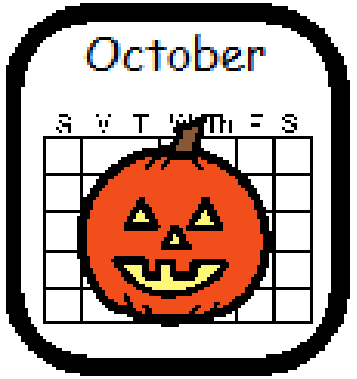

September
S V T W Th F S
4
+2
6

October
S V T W Th F S

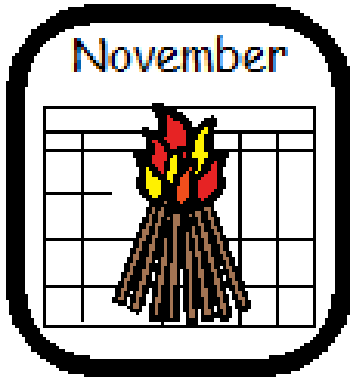
November

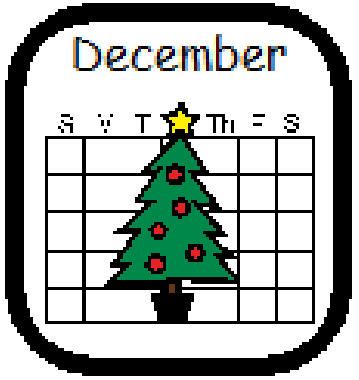

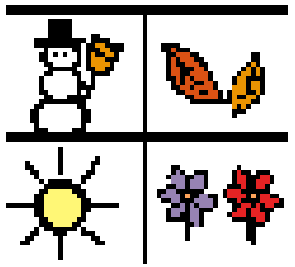

December
S V T Th F S

Seasons

How many seasons are there?

2 3 5 4

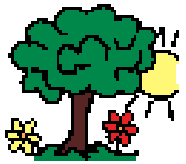

Summer

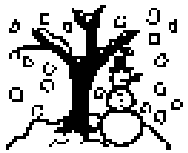

Winter

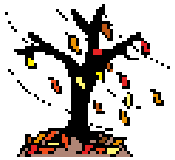

Autumn

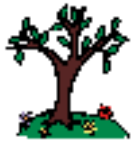

Spring

Can you order the seasons?

Which months are in which seasons?

Answers

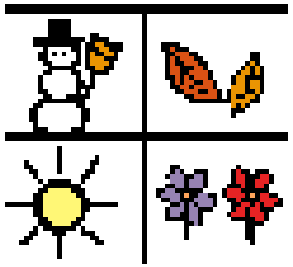

Seasons

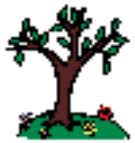

Spring

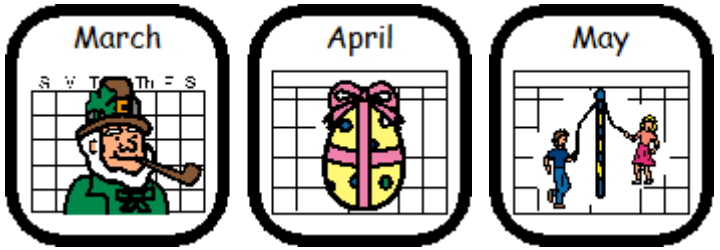

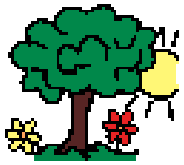

Summer

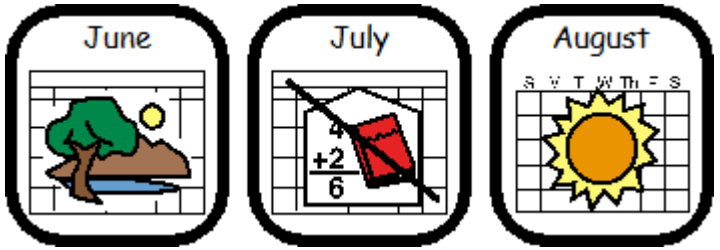

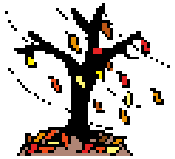

Autumn

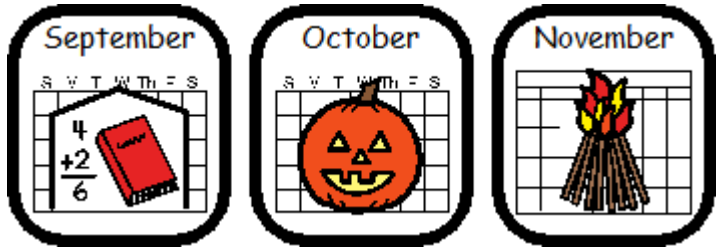

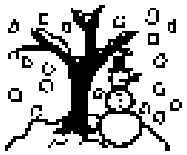

Winter

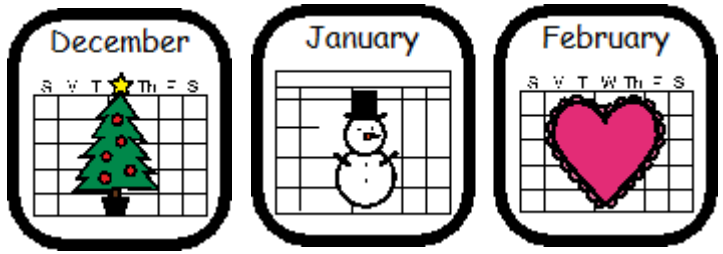

Time

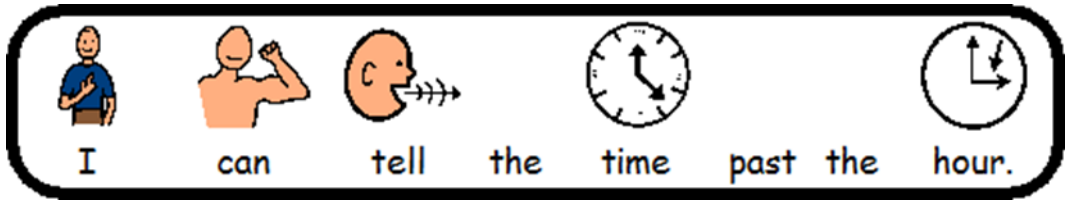

Red

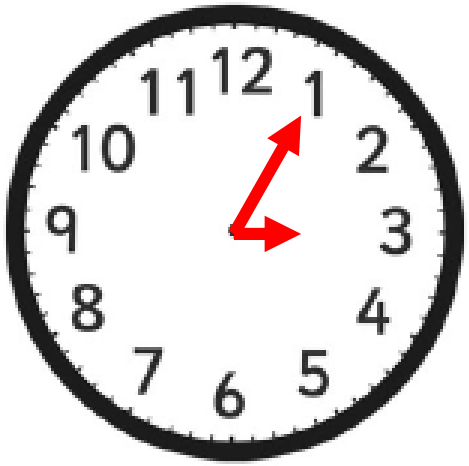

5 minute intervals
and word problems

Green

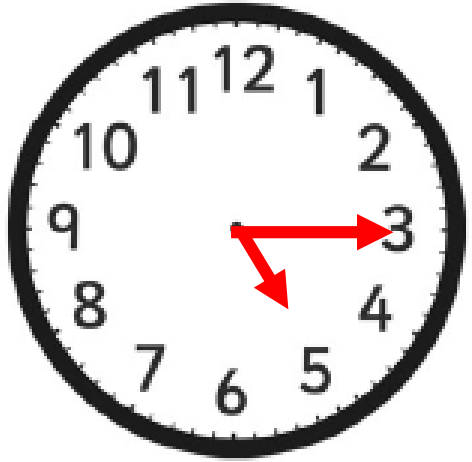

15 minute intervals
and word problems

Purple

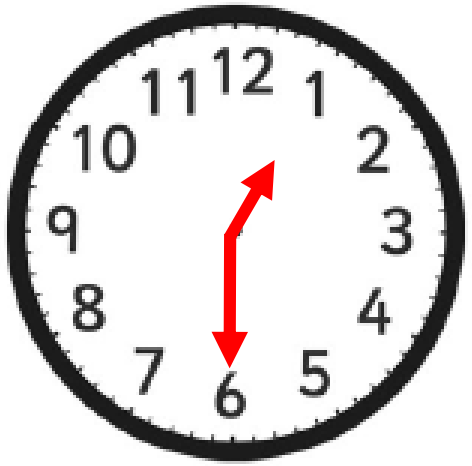

O'clock and half past
Sort activities and
answer questions

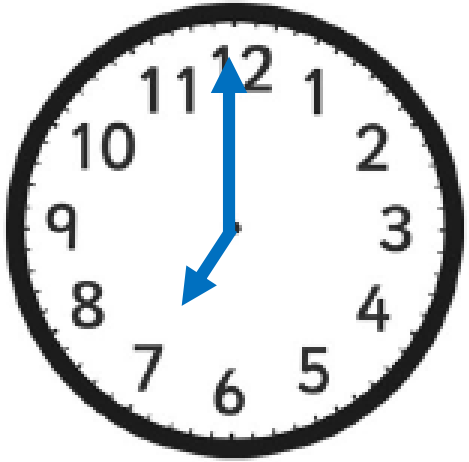

Blue

O'clock
Sort activities

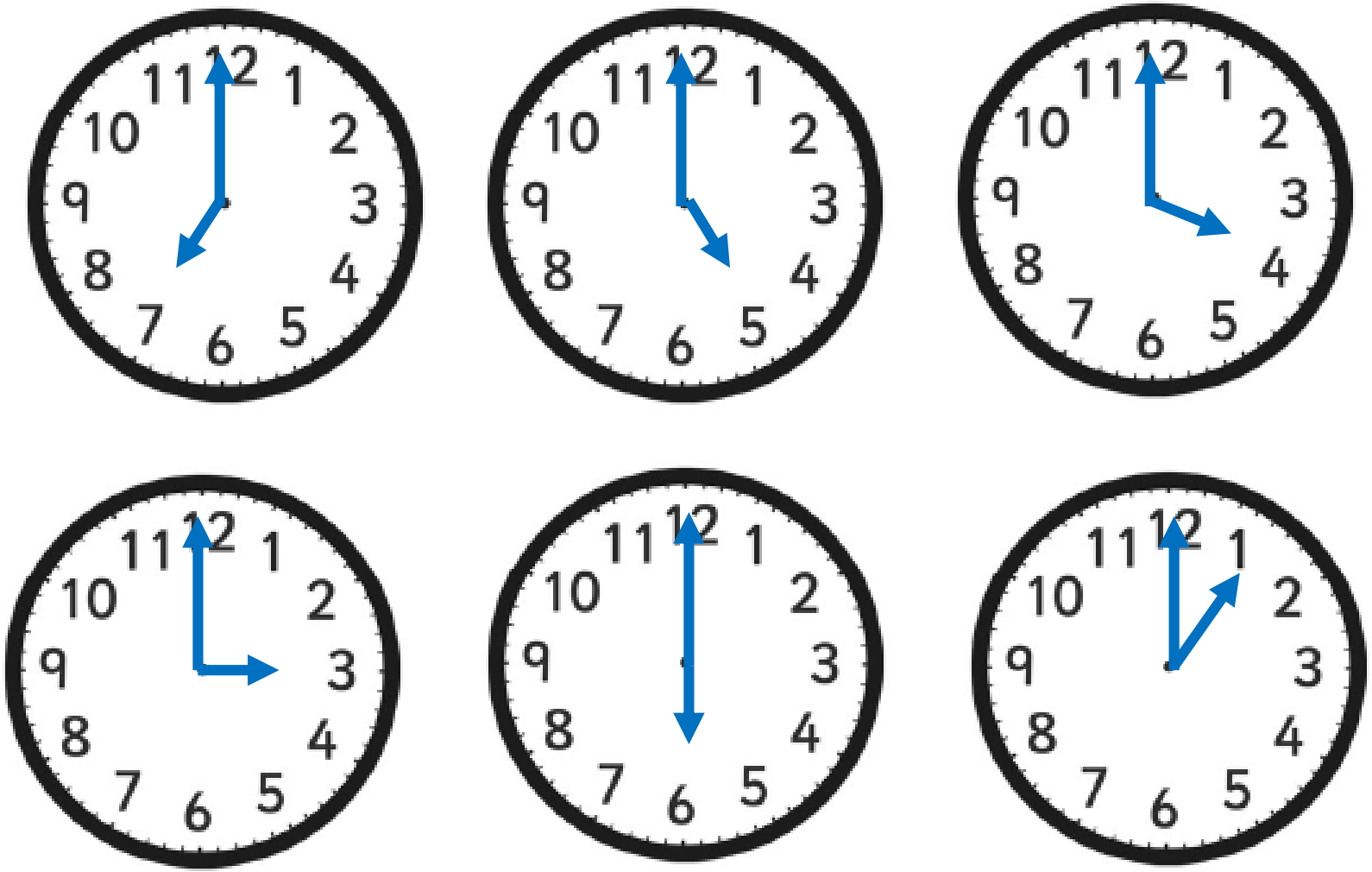

Blue group:

Use a pen and paper to write down the times you can see on the clock face.

_____ O'clock.

Blue group:

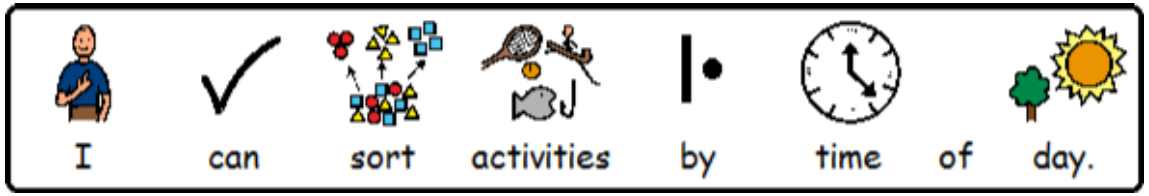

Morning	Afternoon

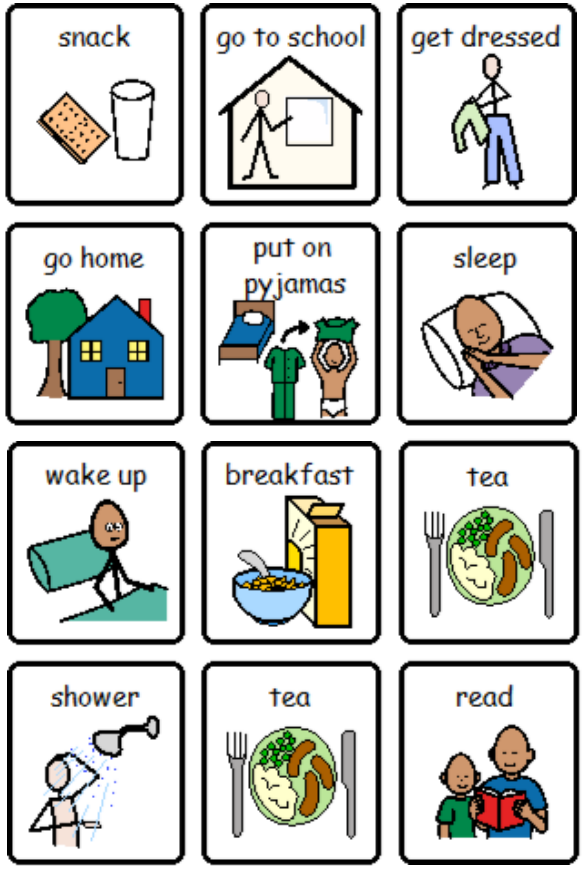

Blue group:

JULY

Sun	Mon	Tue	Wed	Thu	Fri	Sat
1	2	3 birthday	4	5	6	7
8	9	10	11 dentist	12	13	14 cinema
15	16 school holiday	17 school holiday	18 school holiday	19 school holiday	20 school holiday	21 football
22	23 back to school	24	25	26	27 birthday	28 party
29	30	31	1	2	3	4

Blue group:

1. 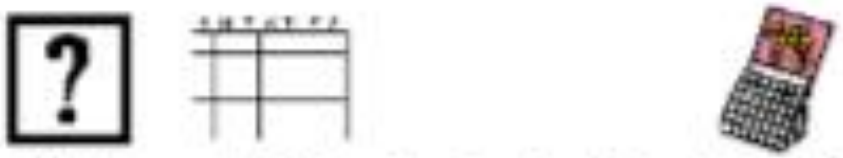

What month is it on the calendar? _____

2. 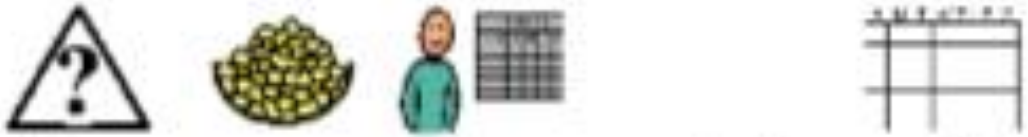

How many days are in the month? _____

3. 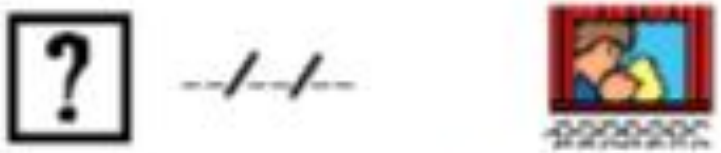

What date is the cinema? _____

4. 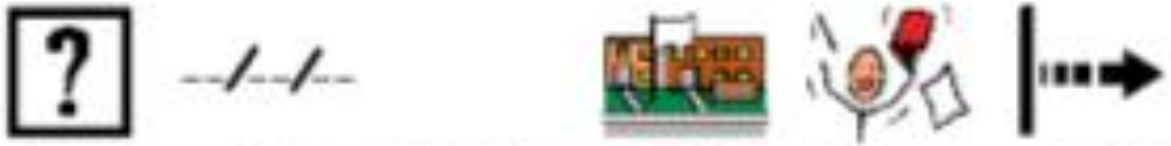

What date does the school holidays start? _____

5.

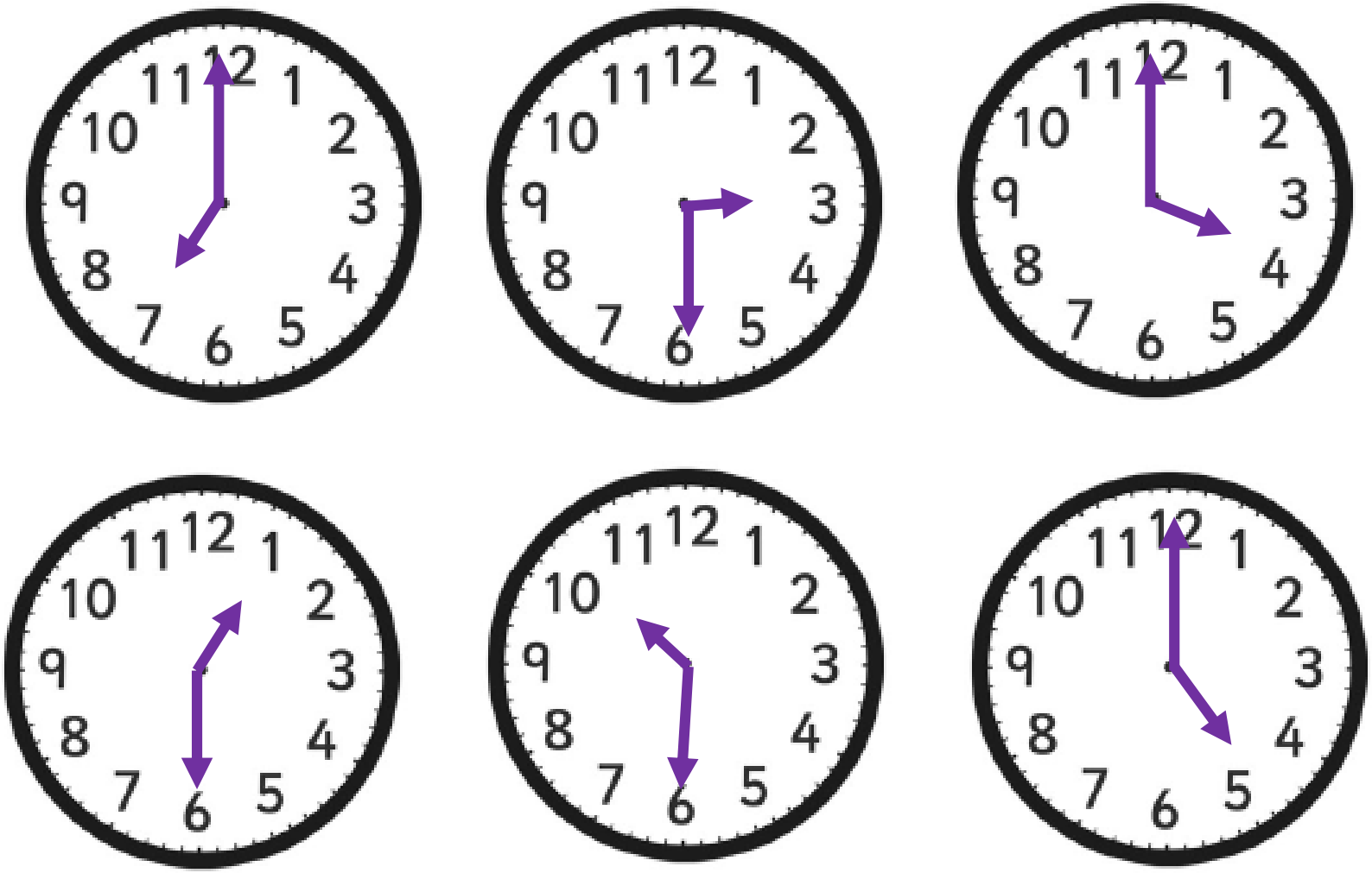

Purple group:

Use a pen and paper to write down the times you can see on the clock face.

O'clock or Half Past

Purple group:

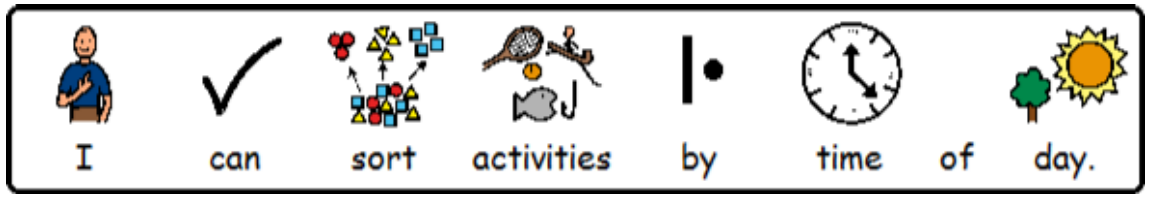

Morning	Afternoon

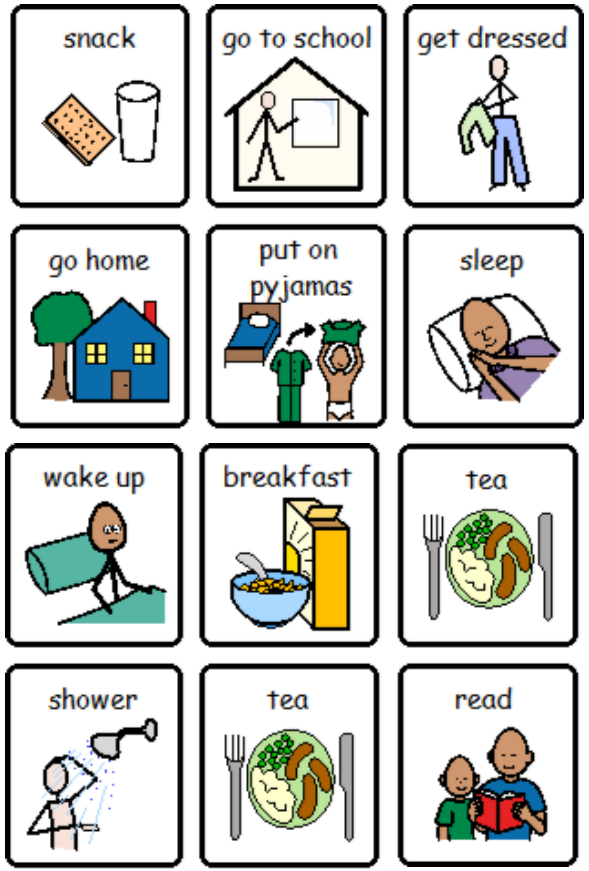

In the morning I wake up and eat _____

Before I go to bed I _____

Purple group:

JULY

Sun	Mon	Tue	Wed	Thu	Fri	Sat
1	2	3 birthday	4	5	6	7
8	9	10	11 dentist	12	13	14 cinema
15	16 school holiday	17 school holiday	18 school holiday	19 school holiday	20 school holiday	21 football
22	23 back to school	24	25	26	27 birthday	28 party
29	30	31	1	2	3	4

Purple group:

1. What month is it on the calendar? _____

2. How many days are in the month? _____

3. What date is the cinema? _____

4. What date does the school holidays start? _____

5. What date is back to school? _____

6. What dates are the birthdays on? _____

7. How many Saturdays are in July? _____

9.

Green group:

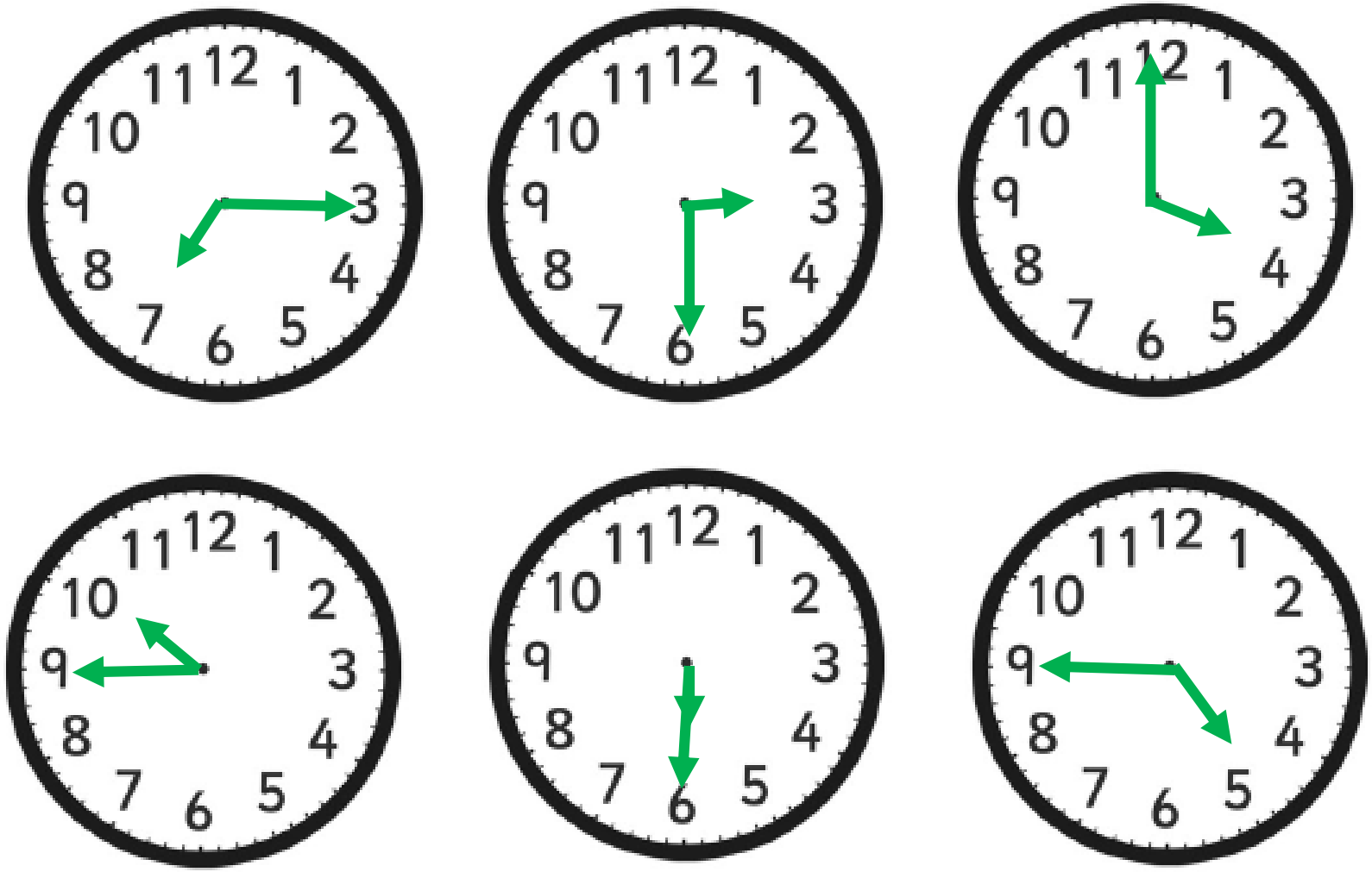

Use a pen and paper to write down the times you can see on the clock face.

O'clock, Quarter past, Half Past, Quarter to _____

Green group:

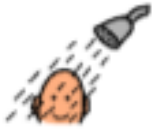

1) Haroon wakes up at 6 o'clock. It takes him one hour to shower and get ready. What time is he ready? _____

2)

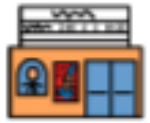

Dawson goes to the cinema at 5 o'clock. The film lasts for one and a half hours. What time does it finish? _____

3)

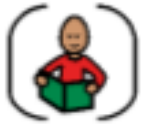

Gerald gets a new reading book at 7 o'clock. It takes him one hour and fifteen minutes

to read it. What time does he finish it? _____

4)

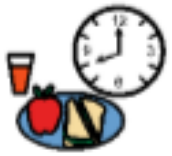

Haroon starts eating his lunch at 12 o'clock. It takes him 30 minutes. What time does he finish? _____

5) Dawson helps his mum with the cleaning! He starts at 4 o'clock and cleans for an hour and a half. What time does he finish? _____

Learning Objective:

Solve word problems using time.

Write out the sentences and fill in the missing times.

Green group:

JULY

Sun	Mon	Tue	Wed	Thu	Fri	Sat
1	2	3 birthday	4	5	6	7 park
8	9	10	11 dentist	12	13	14 cinema
15	16 school holiday	17 school holiday	18 school holiday	19 school holiday	20 school holiday	21 football
22	23 back to school	24	25	26	27 birthday	28 party
29	30	31	1	2	3	4

Green group:

1. What month is it on the calendar? _____
2. How many days are in the month? _____
3. What date is the cinema on the calendar? _____
4. What date does the school holidays start?_____
5. What date is back to school? _____
6. What dates are the birthdays on?

_____

_____

7. Can you put these dates of the calendar:

5th July- shopping

26th July - vets

8.The swimming pool is only open on Saturdays and Sundays, how many days will it be open in July? _____

9. What day is the 16th July? _____

Red group:

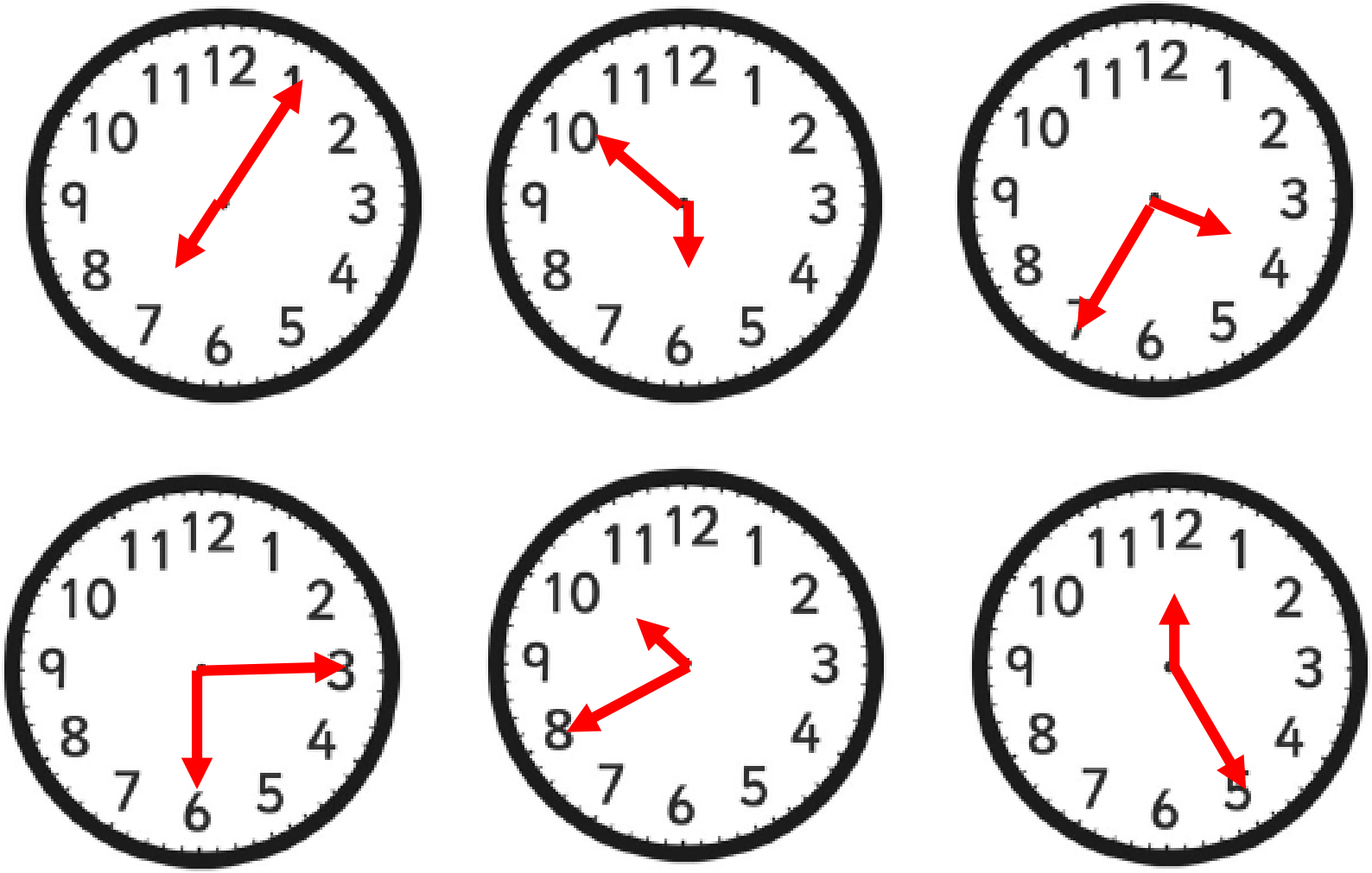

Use a pen and paper to write down the times you can see on the clock face.

Five minute intervals

Red group:

1)

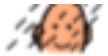

Connor wakes up at 6 o'clock. It takes him one hour and a half to shower and get ready. What time is he ready? _____

2)

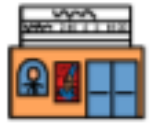

Elle goes to the cinema at 5 o'clock. The film lasts for two and a quarter hours. What time does it finish? _____

3)

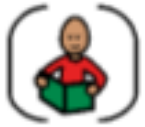

Tiger Lily starts reading her book at 7 o'clock it takes her 1 hour and 25 minutes to finish, what time is it? _____

4)

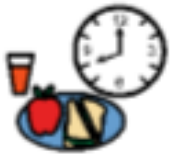

Connor starts eating his lunch at 12 o'clock. It takes him 40 minutes. What time does he finish? _____

5)

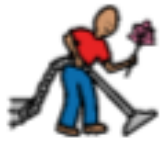

Connor helps his mum with the cleaning! He starts at ten past 4 and cleans for 70 minutes. What time does he finish? _____

6) Elle gets the bus at quarter to 8. It takes her 90 minutes to get to school. What time does she arrive? _____

Learning Objective:

Solve word problems using time.

Write out the sentences and fill in the missing times.

Red group:

JULY

Sun	Mon	Tue	Wed	Thu	Fri	Sat
1	2	3 birthday	4 party	5	6	7 park
8 football	9	10	11 dentist	12	13	14 cinema
15	16 school holiday	17 school holiday	18 school holiday	19 school holiday	20 school holiday	21 football
22	23 back to school	24	25	26	27 birthday	28 party
29	30 birthday	31	1	2	3	4

Red group:

1. What month is it on the calendar? _____
2. How many days are in the month? _____
3. What date is the park on the calendar? _____
4. What date does the school holidays start?_____
5. What date is back to school? _____
6. What dates are the birthdays on?

_____

_____

7. Can you put these dates on the calendar:

5th- shopping

26th- vets

29th- party

8. The swimming pool is only open on Saturdays and Sundays, how many days will it be open in July? _____

9. What day is the 13th July? _____